Counting Coins

How well can you count coin values and use coins to make purchases? Review the tips on the next few cards. Then complete the tasks on the remaining cards to find out!

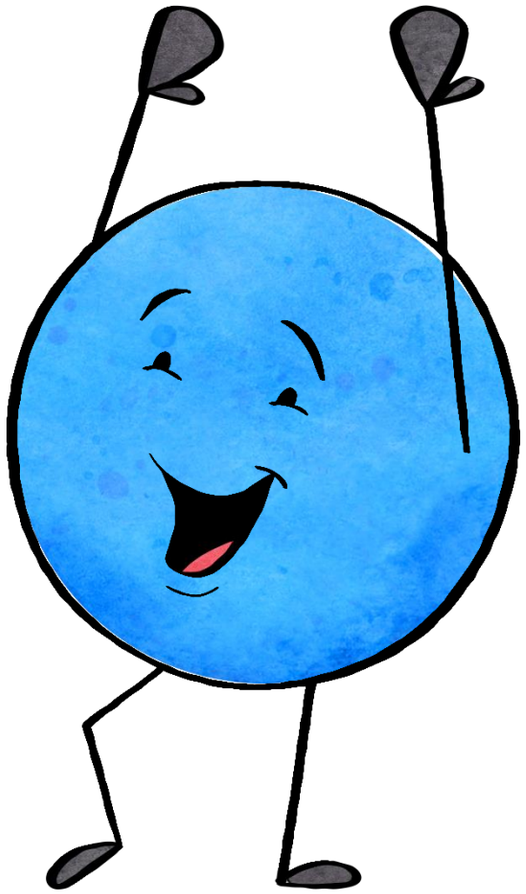

Click NEXT to begin.

©2022 Laura Candler's Teaching Resources - www.lauracandlerontpt.com

Some tasks will require you to find the total money value of a group of coins. Click Next to find step-by-step directions that explain how to do this.

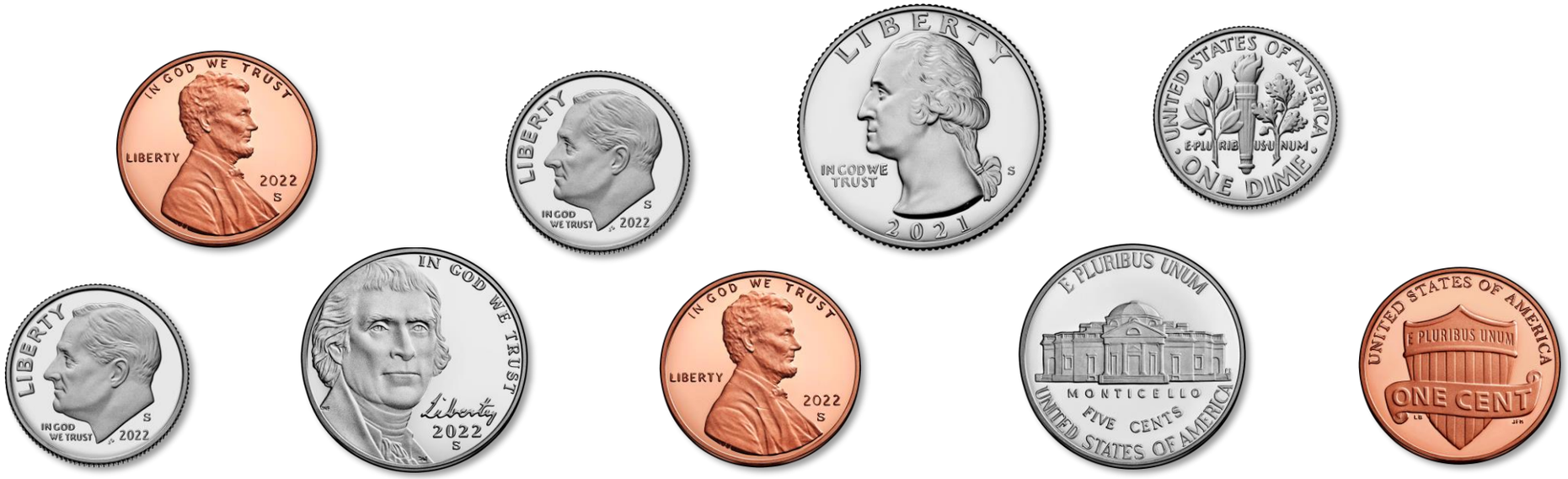

©2022 Laura Candler's Teaching Resources - www.lauracandlerontpt.com

First, sort the coins so the same types of coins are together. Count the number of coins in each group.

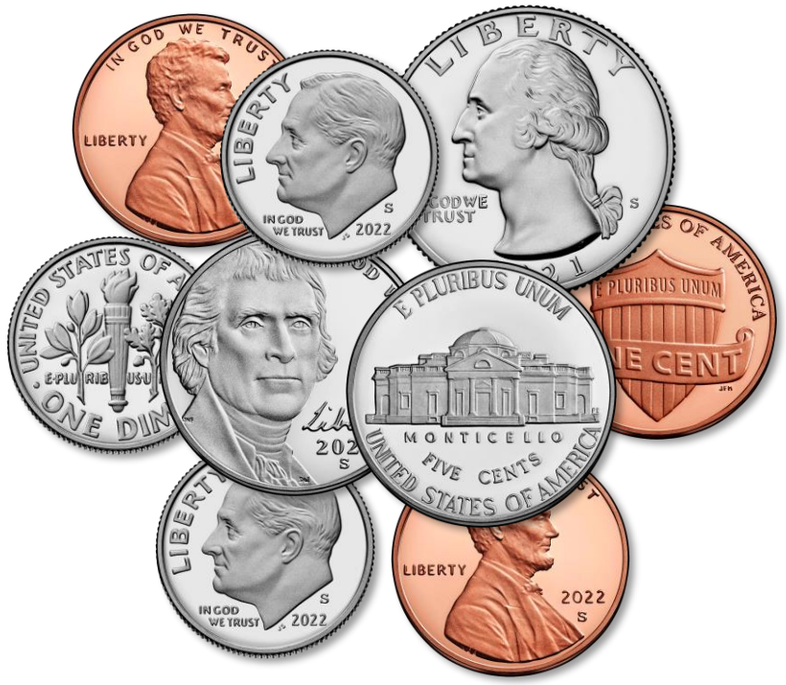

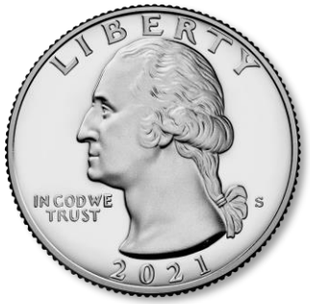

1 quarter

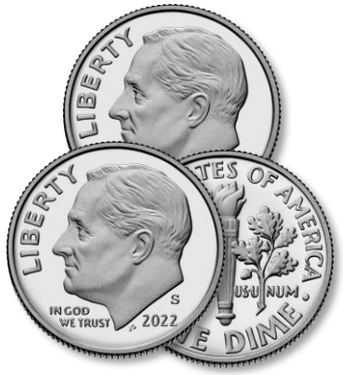

3 dimes

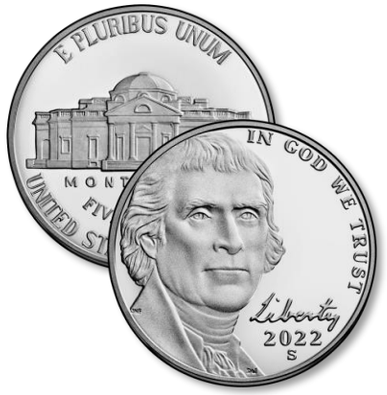

2 nickels

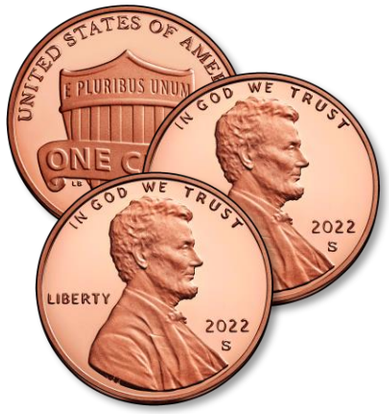

3 pennies

Next, figure out the value of each group of coins.

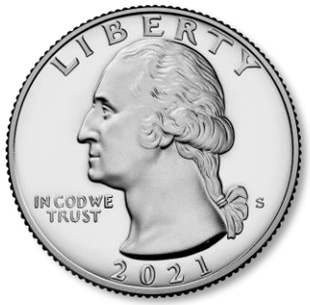

1 quarter

25¢

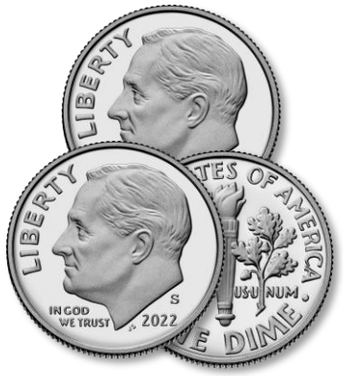

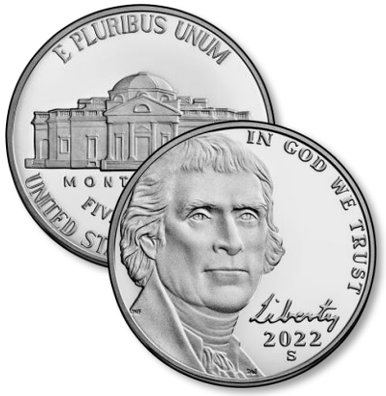

3 dimes

30¢

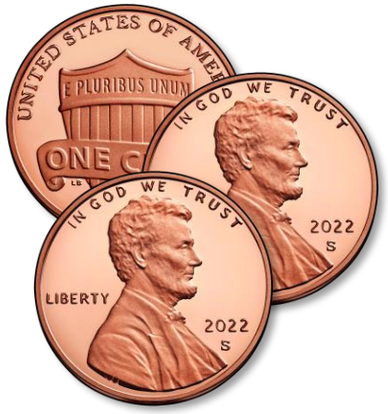

2 nickels

10¢

3 pennies

3¢

Tip: You can use skip counting, addition, or multiplication to find the value of each group.

©2022 Laura Candler's Teaching Resources - www.lauracandlerontpt.com

Finally, add the values of all 4 groups to find the total amount of money.

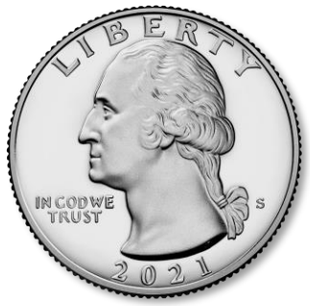

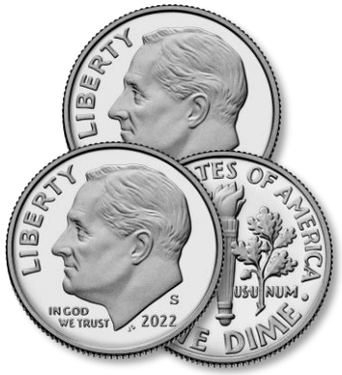

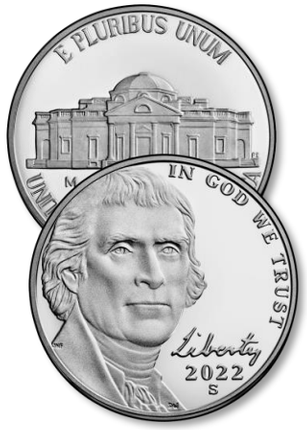

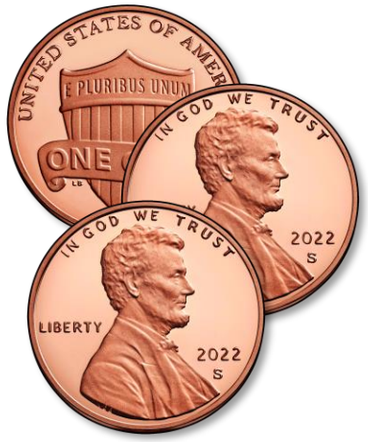

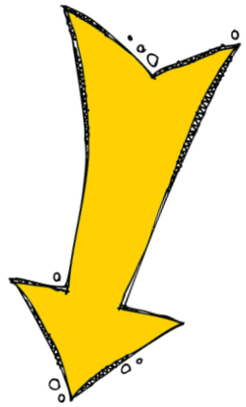

25¢ + 30¢ + 10¢ + 3¢ = 68¢

The total coin value is 68 cents. This amount could also be written as $0.68.

©2022 Laura Candler's Teaching Resources - www.lauracandlerontpt.com

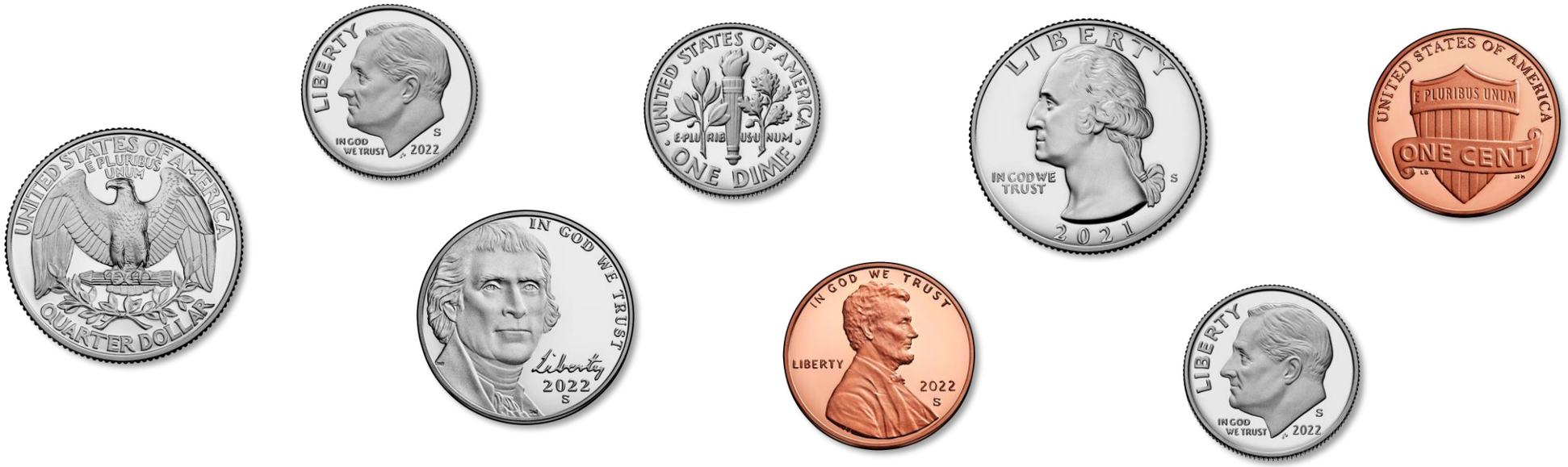

Your Turn! Drag the coins into groups and count their total value. Enter the amount in two different ways below.

$0.87

Total Value

87¢

Click Submit to check your answers.

©2022 Laura Candler's Teaching Resources - www.lauracandlerontpt.com

Ready to test your skills?

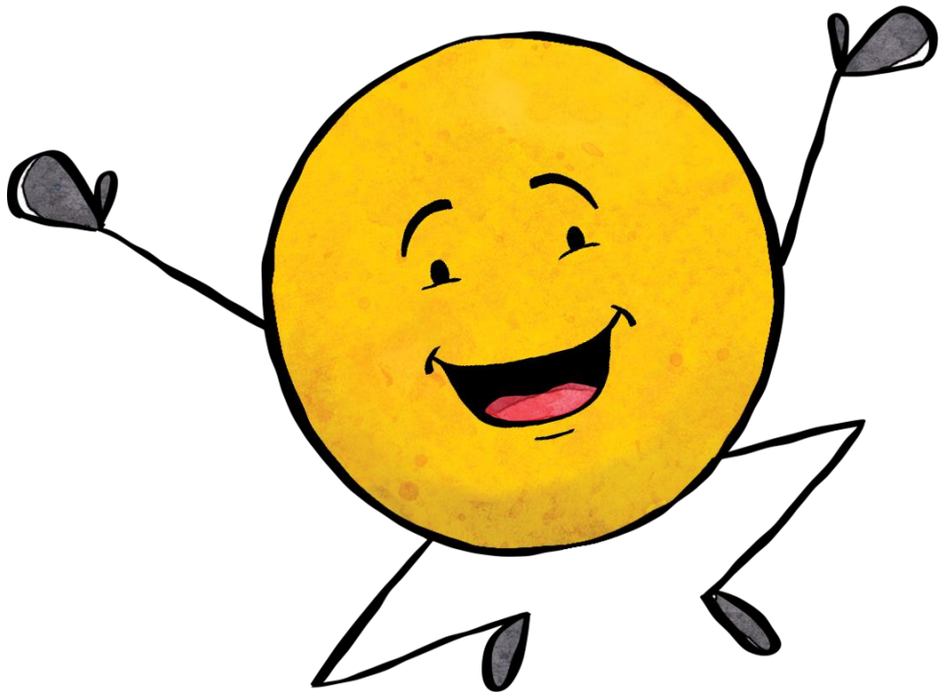

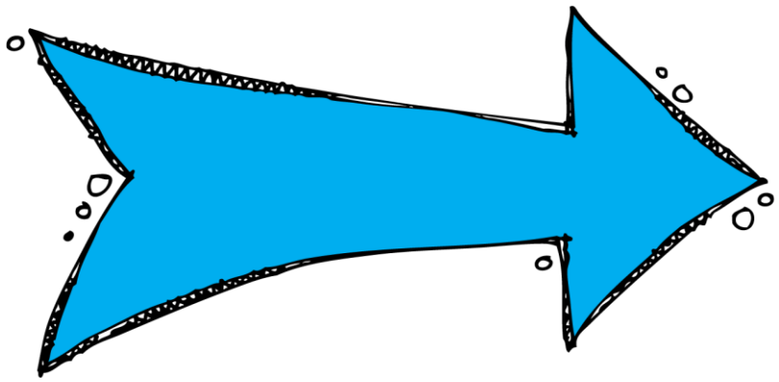

Click NEXT to begin.

©2022 Laura Candler's Teaching Resources - www.lauracandlerontpt.com

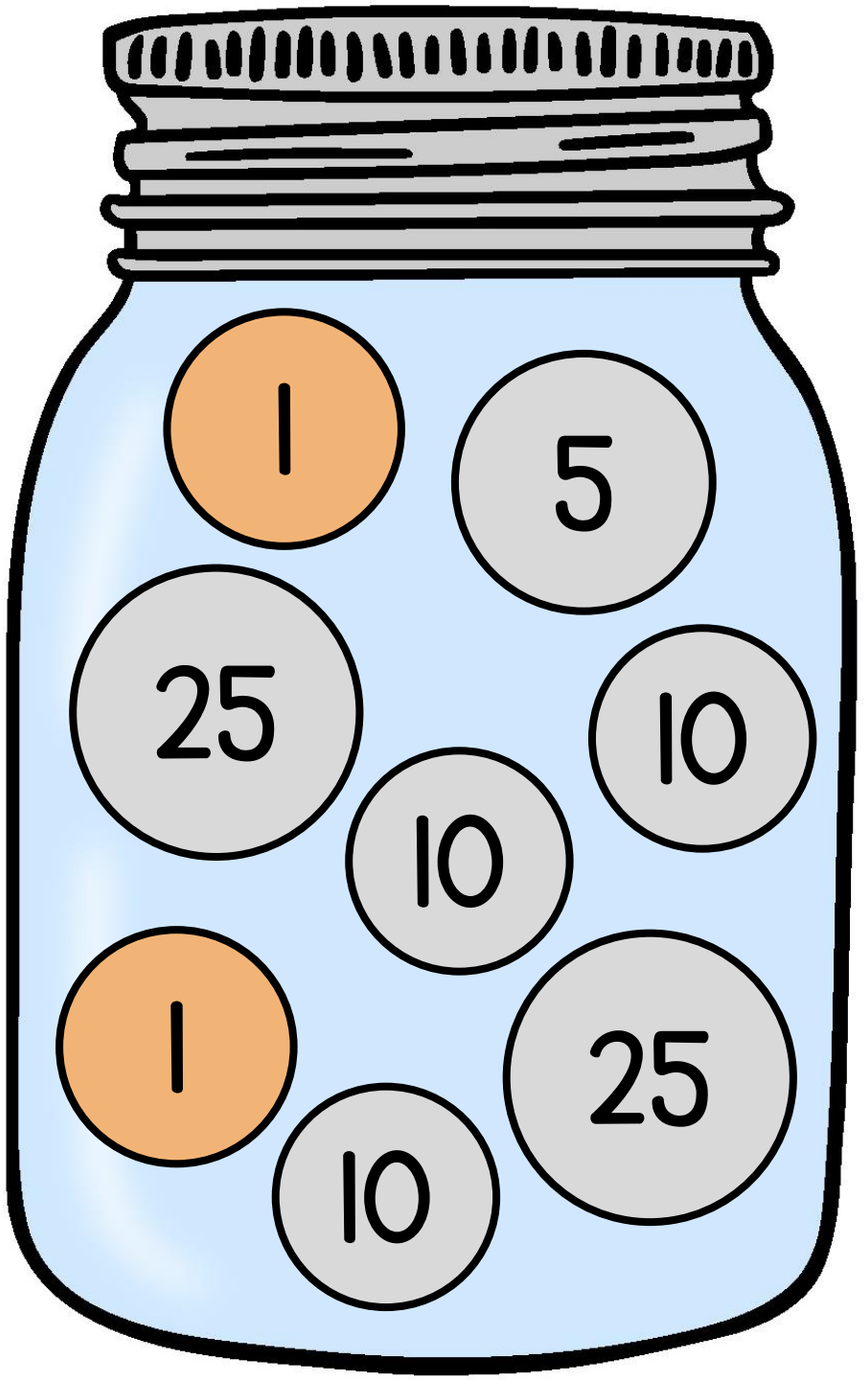

Count the value of the coins. Enter the total amount below.

$ 0 . 8 7

©2022 Laura Candler's Teaching Resources - www.lauracandlerontpt.com

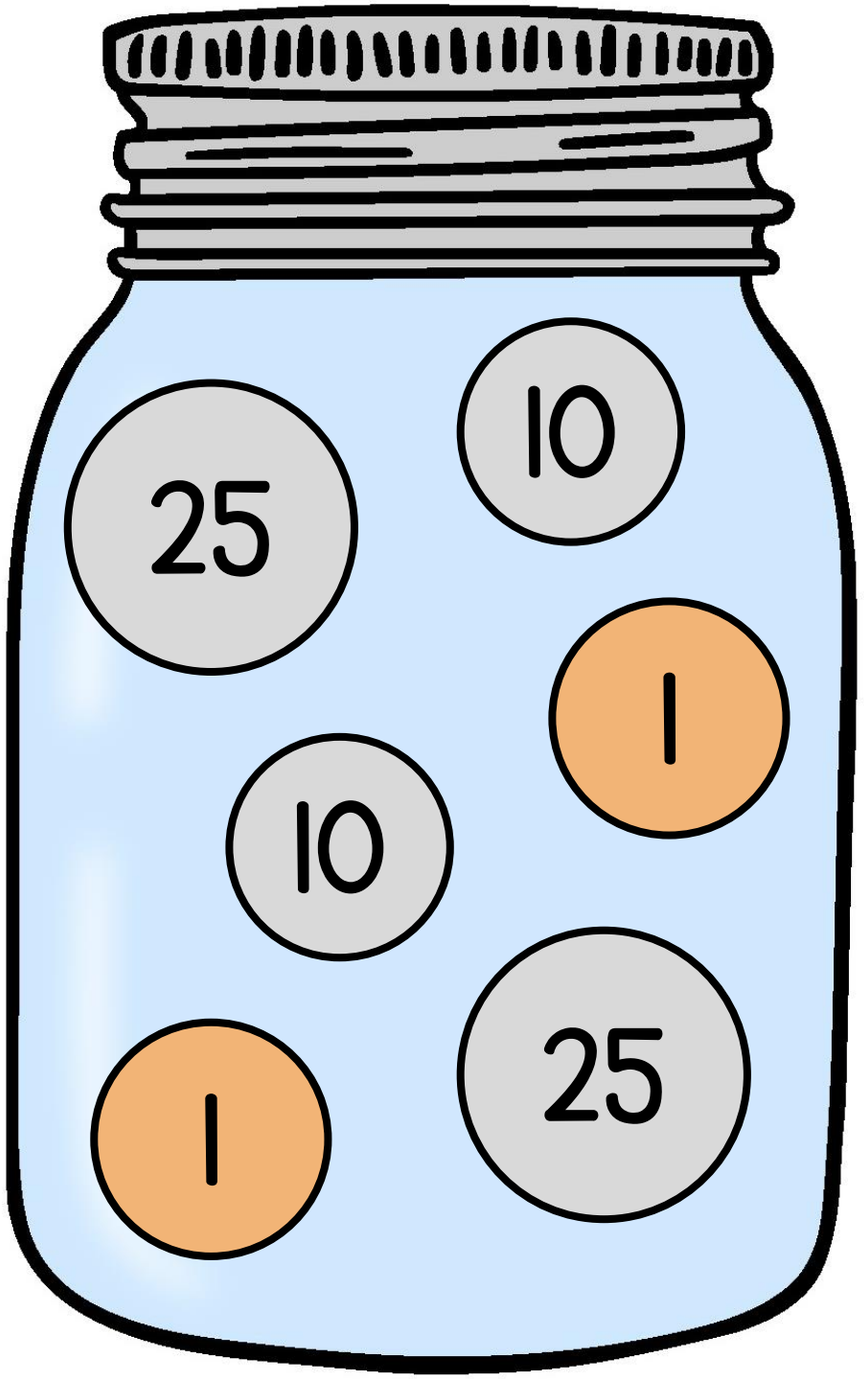

Count the value of the coins. Enter the total amount below.

$ 0 . 7 2

©2022 Laura Candler's Teaching Resources - www.lauracandlerontpt.com

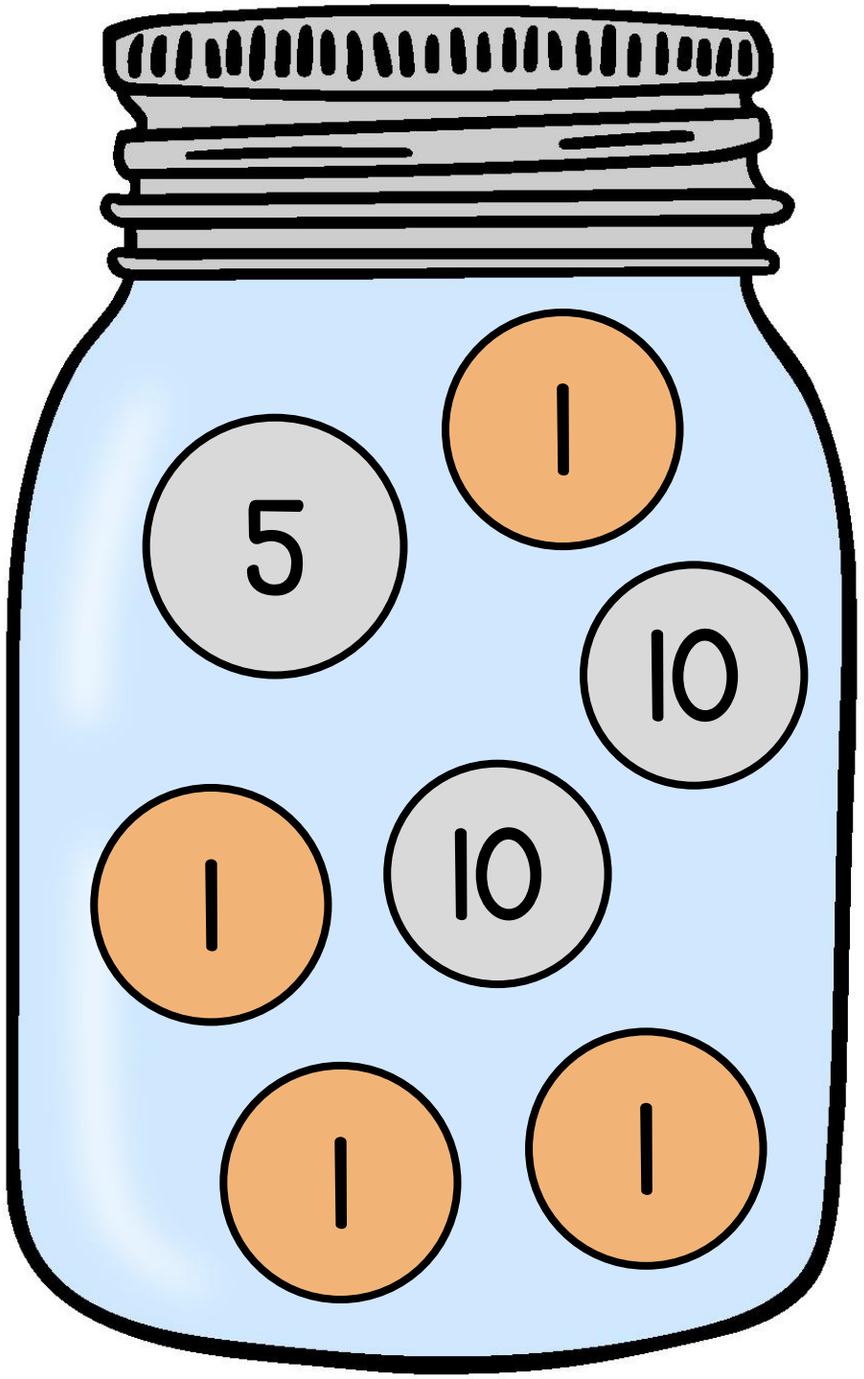

Count the value of the coins. Enter the total amount below.

$ 0 . 2 9

©2022 Laura Candler's Teaching Resources - www.lauracandlerontpt.com

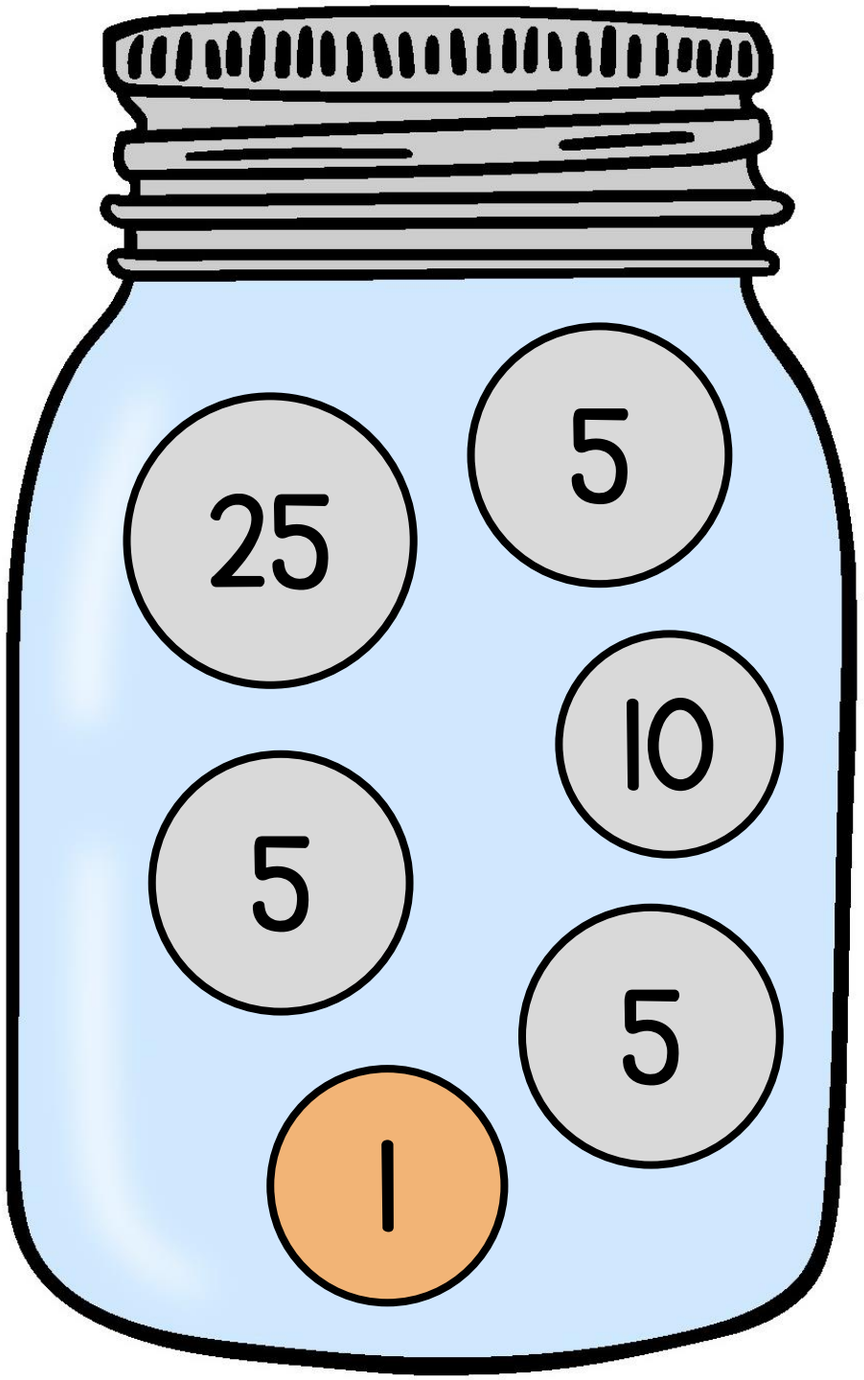

Count the value of the coins. Enter the total amount below.

$ 0 . 5 1

©2022 Laura Candler's Teaching Resources - www.lauracandlerontpt.com

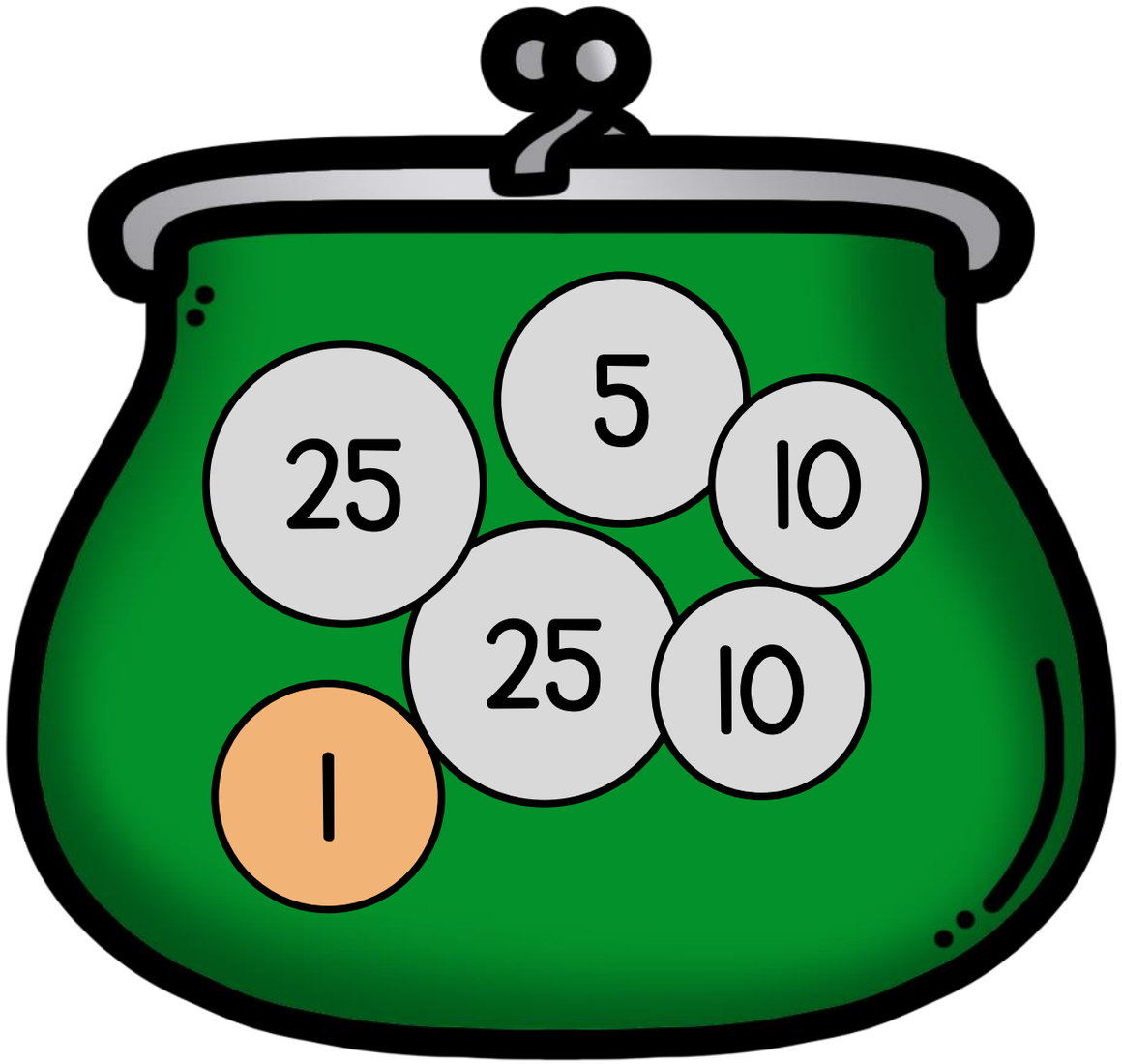

Count the value of the coins.
Enter the total amount below.

76 ¢

©2022 Laura Candler's Teaching Resources - www.lauracandlerontpt.com

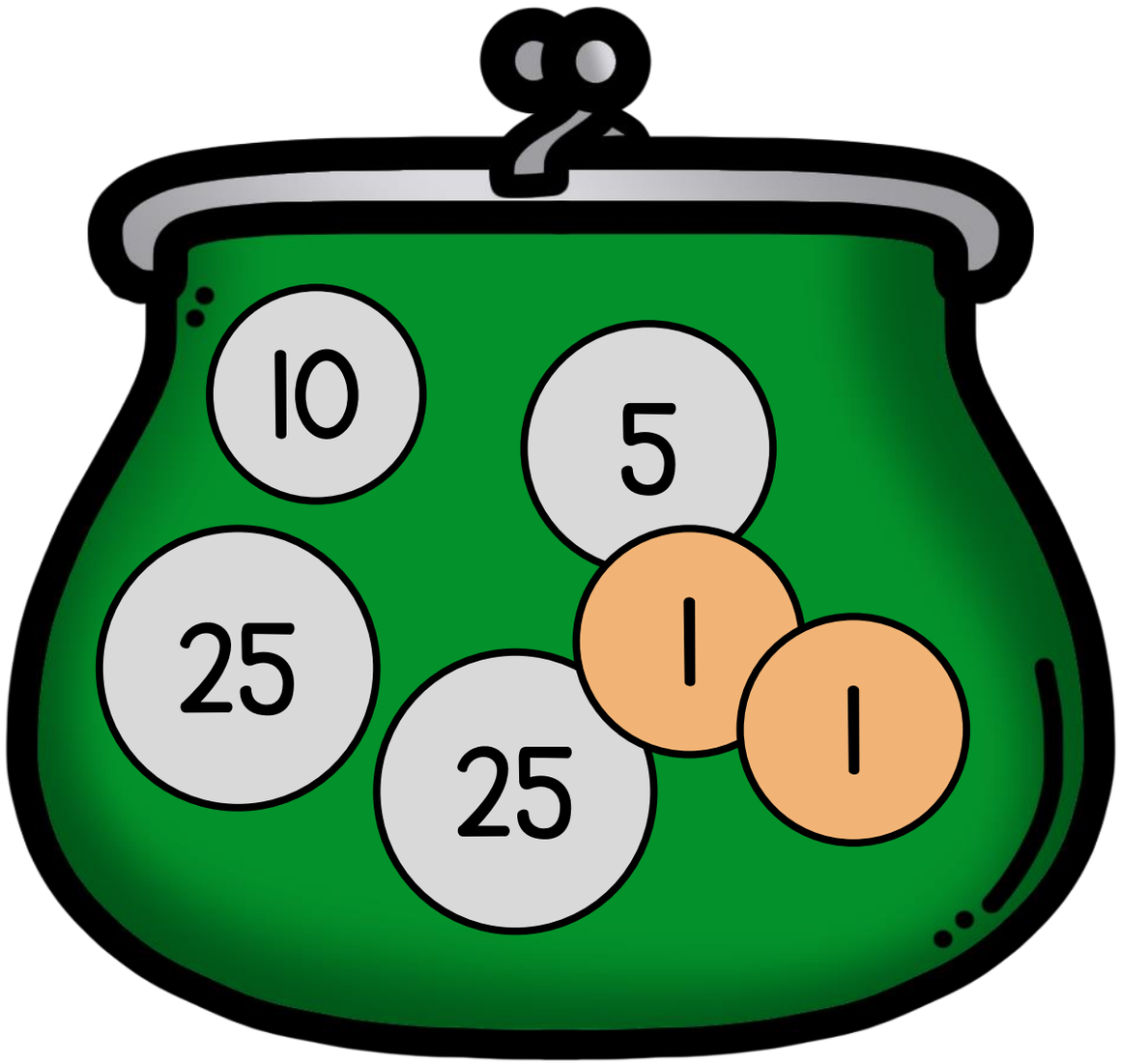

Count the value of the coins.
Enter the total amount below.

67 ¢

©2022 Laura Candler's Teaching Resources - www.lauracandlerontpt.com

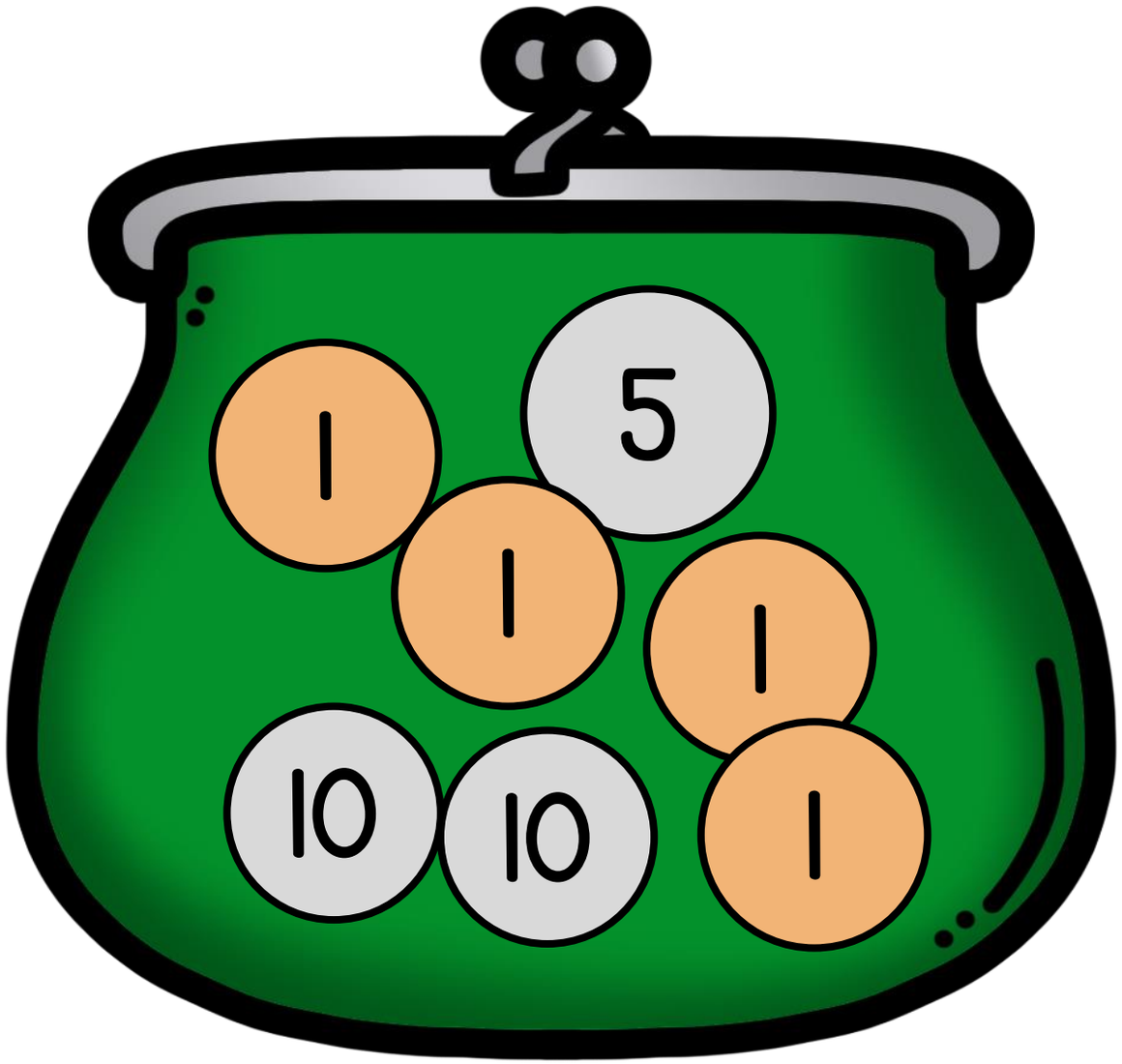

Count the value of the coins.
Enter the total amount below.

29 ¢

©2022 Laura Candler's Teaching Resources - www.lauracandlerontpt.com

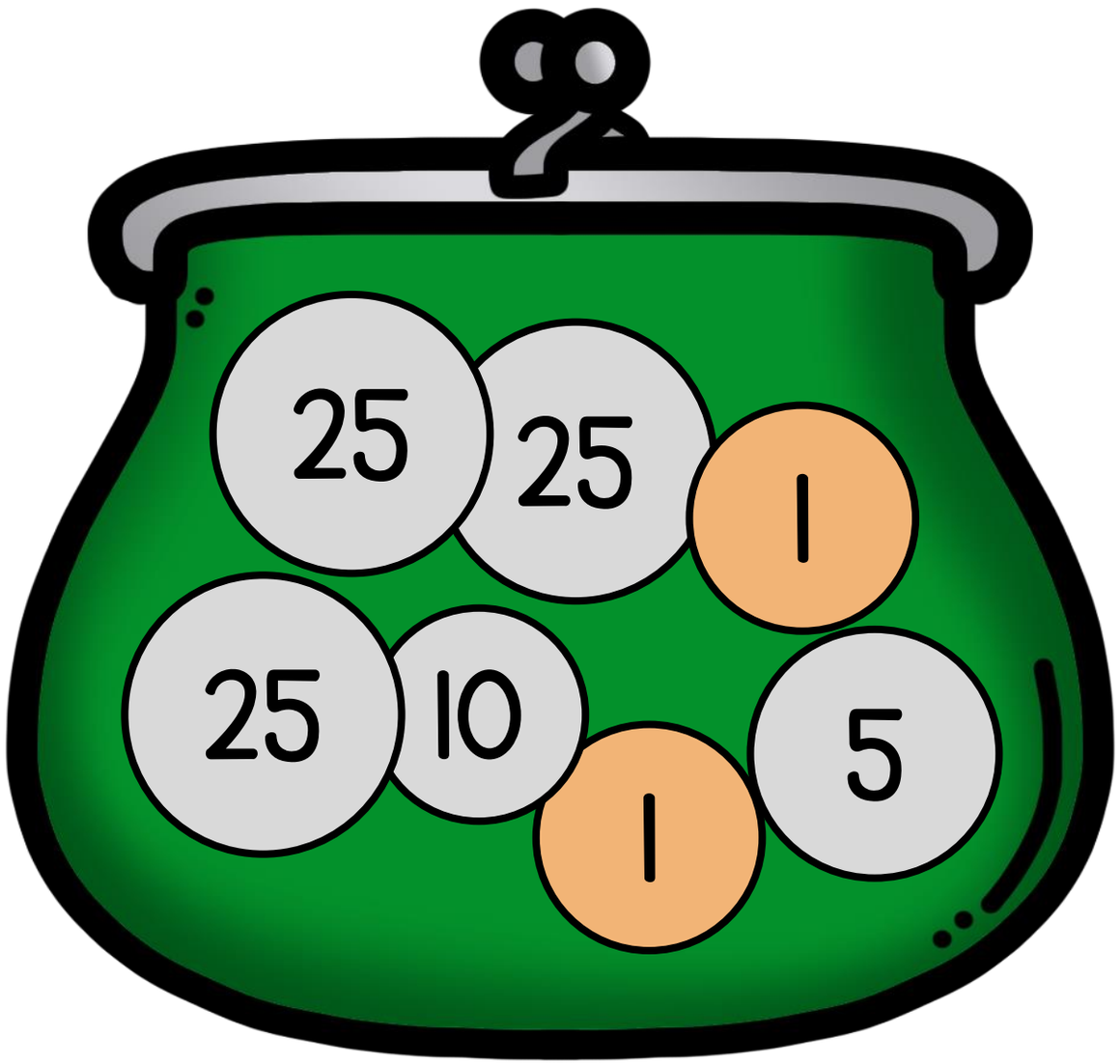

Count the value of the coins.
Enter the total amount below.

92 ¢

©2022 Laura Candler's Teaching Resources - www.lauracandlerontpt.com

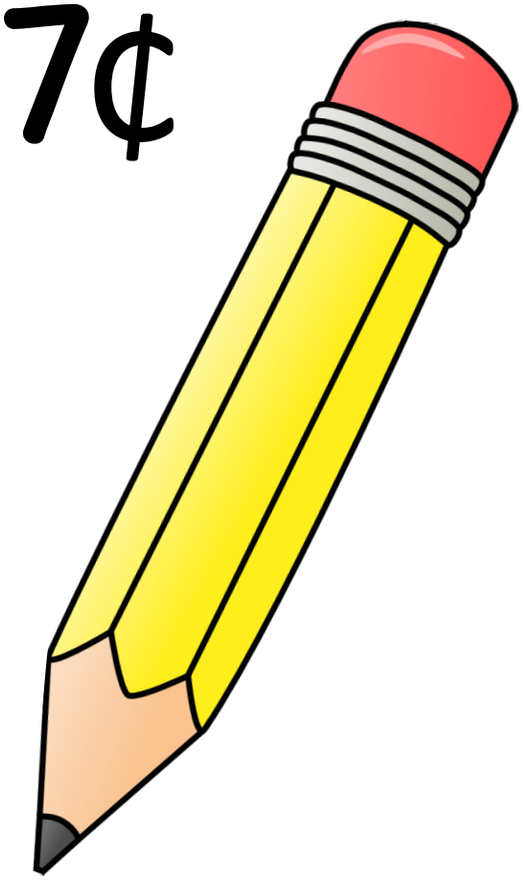

Pay for the pencil using exactly 4 coins.
Drag the correct coins into the box.

37¢

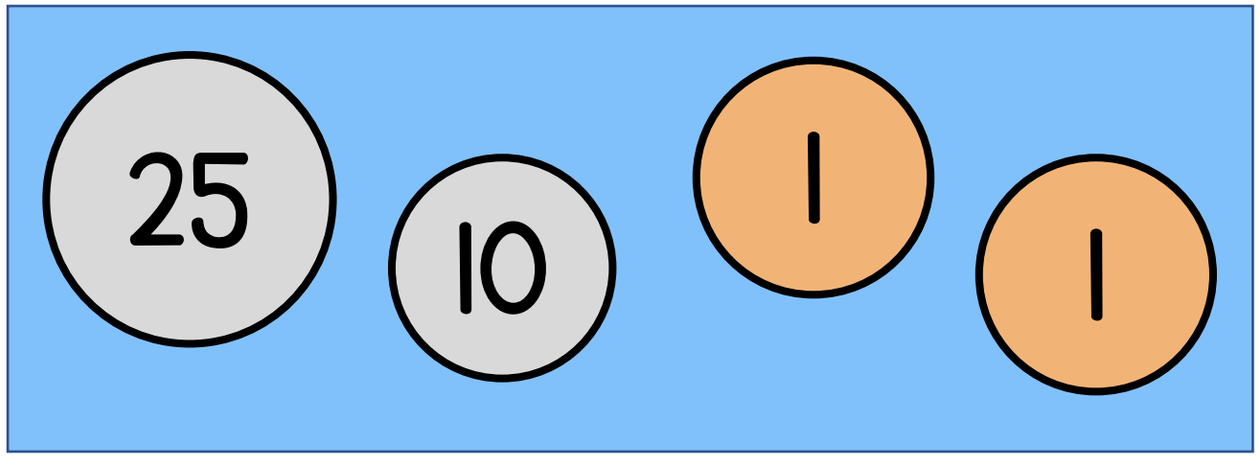

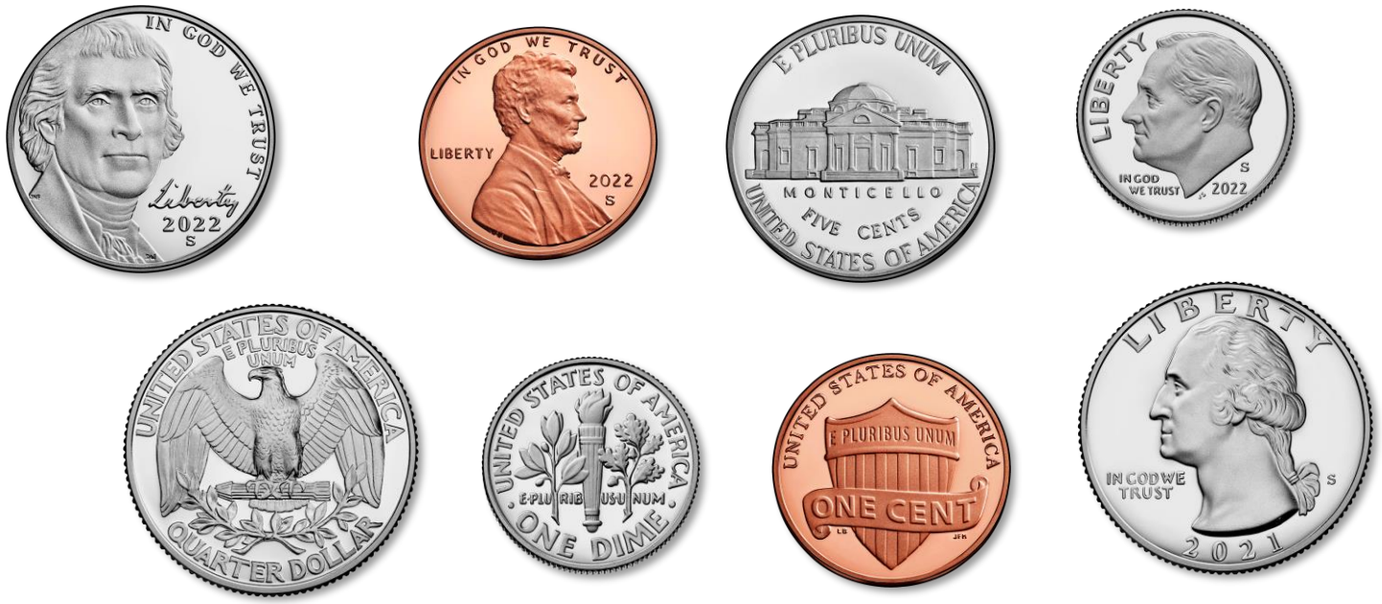

©2022 Laura Candler's Teaching Resources - www.lauracandlerontpt.com

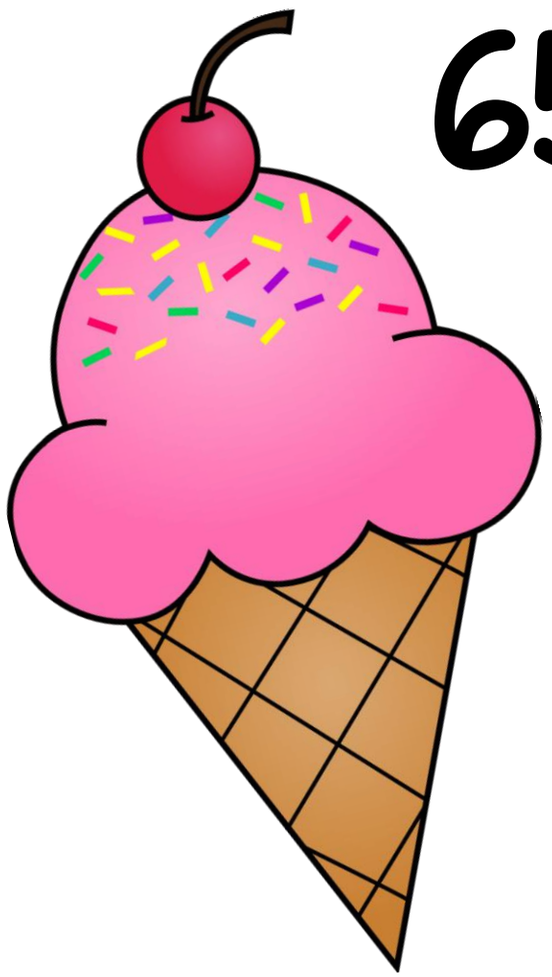

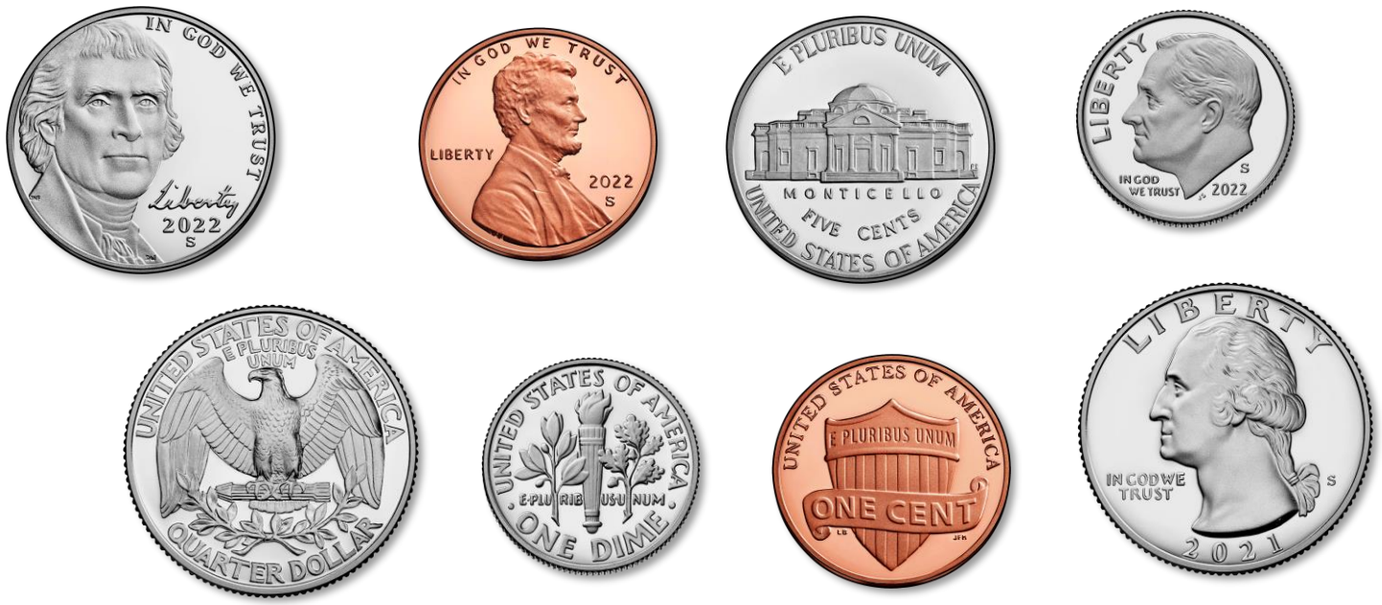

Pay for the ice cream using exactly 4 coins. Drag the correct coins into the box.

65¢

25 25 10 5

©2022 Laura Candler's Teaching Resources - www.lauracandlerontpt.com

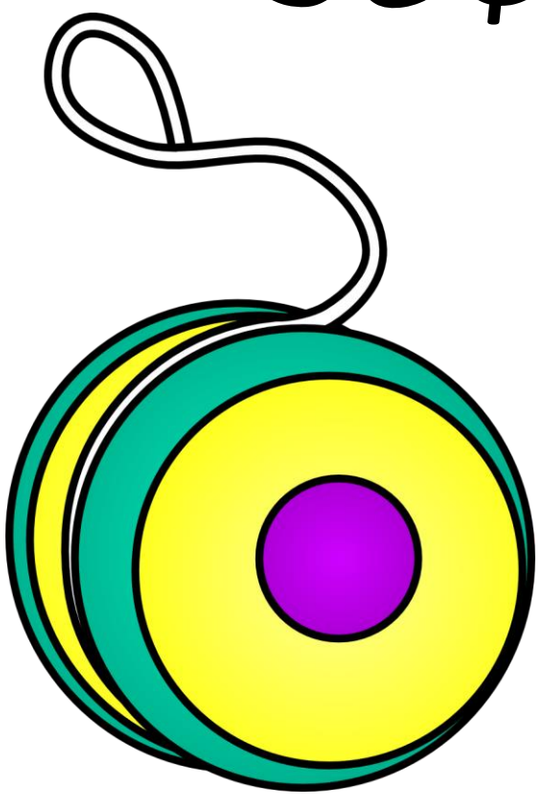

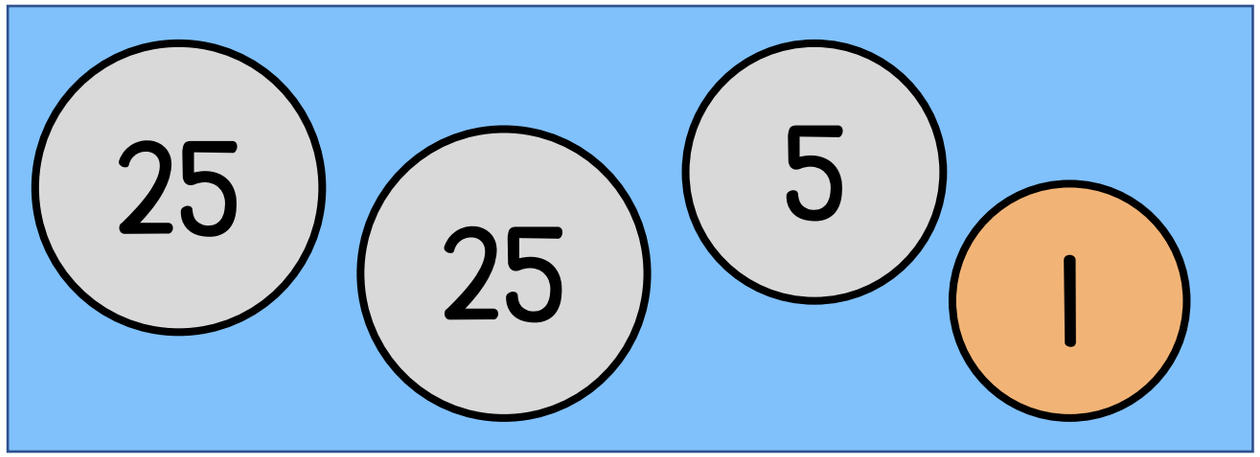

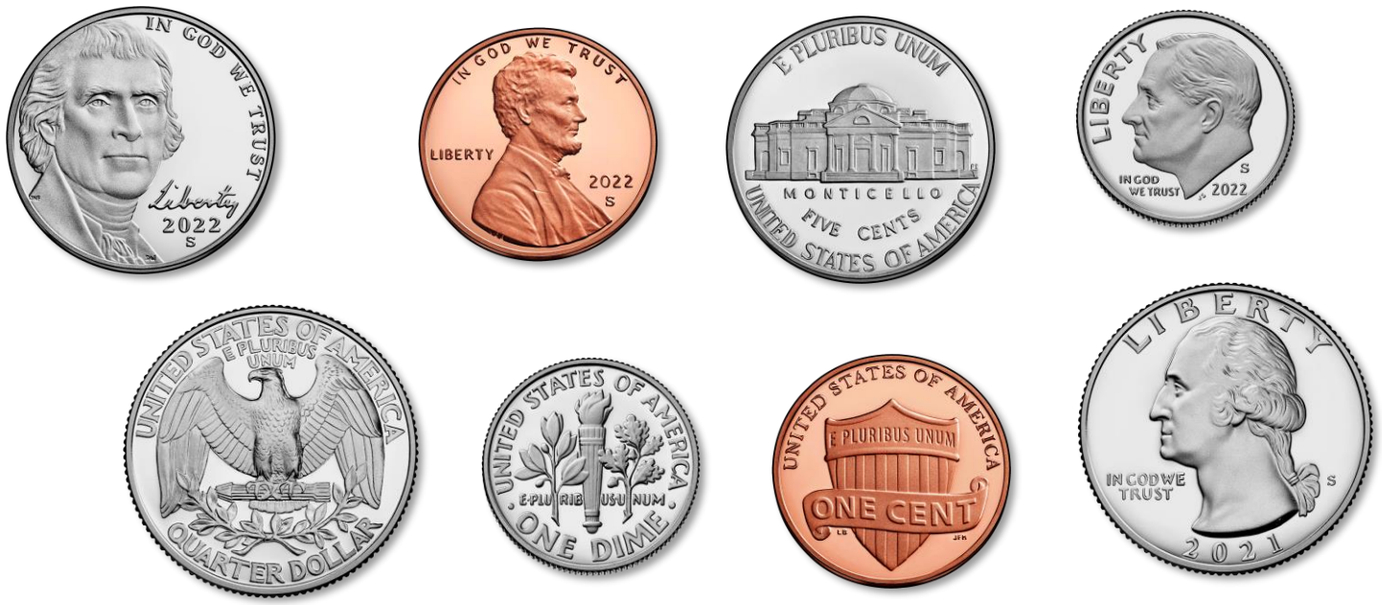

Pay for the yoyo using exactly 4 coins.
Drag the correct coins into the box.

56¢

©2022 Laura Candler's Teaching Resources - www.lauracandlerontpt.com

Pay for the top using exactly 4 coins.
Drag the correct coins into the box.

$0.46

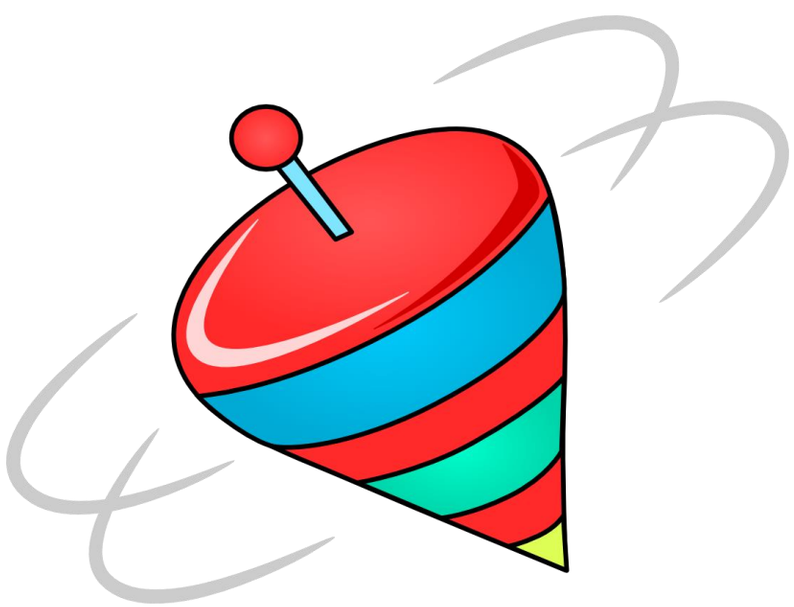

25	10	10	1

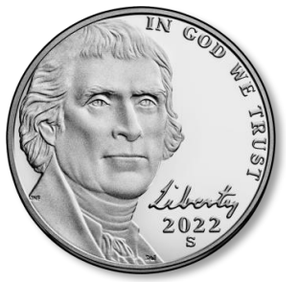

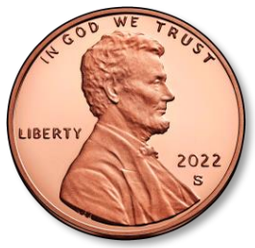

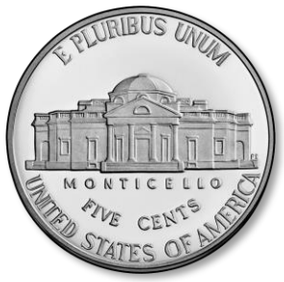

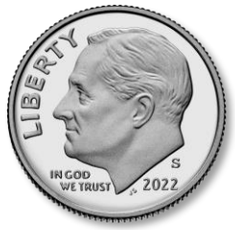

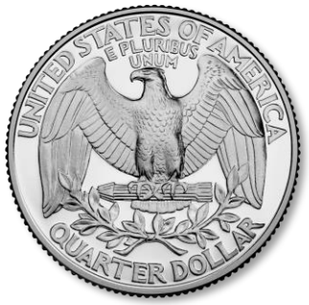

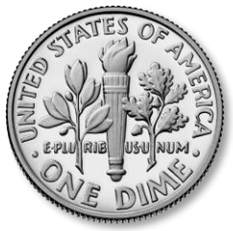

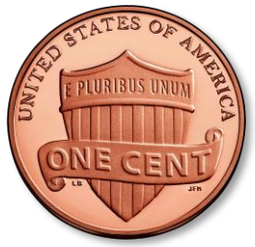

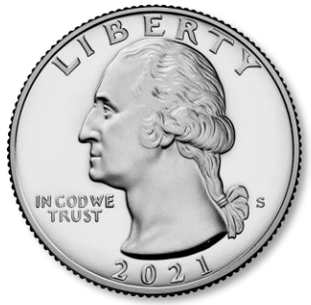

©2022 Laura Candler's Teaching Resources - www.lauracandlerontpt.com

How many dimes equal two quarters? Drag the correct number of dimes into the box.

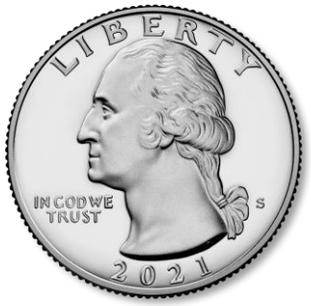

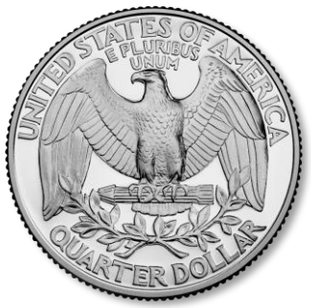

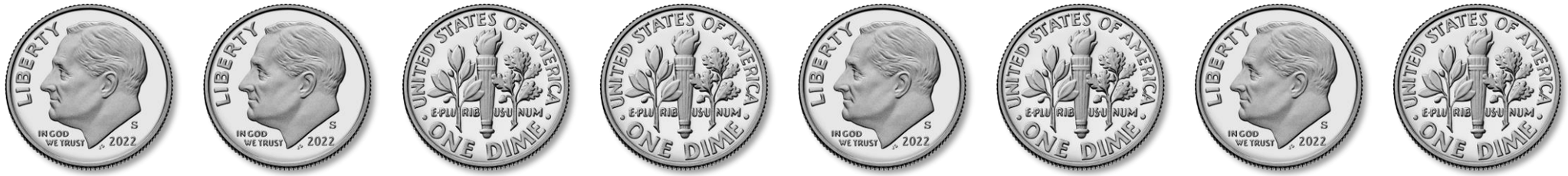

=

10 10 10 10 10

How many nickels equal three dimes? Drag the correct number of nickels into the box.

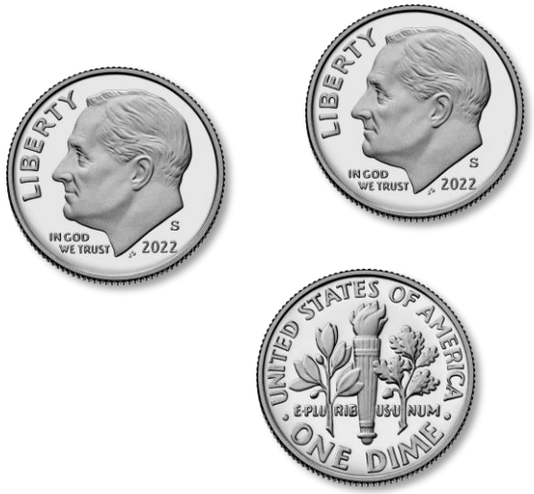

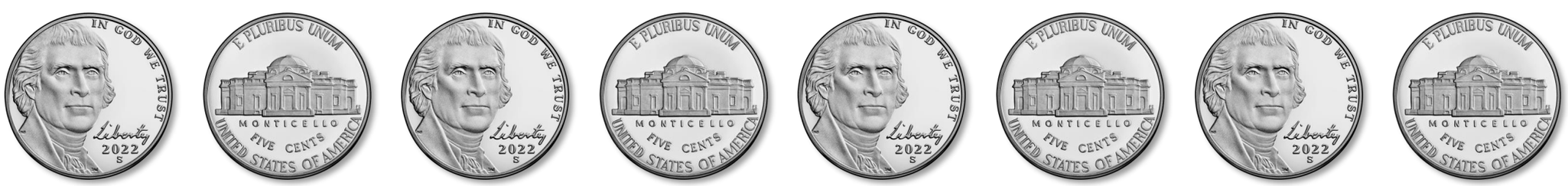

=

5	5	5
5	5	5

©2022 Laura Candler's Teaching Resources - www.lauracandlerontpt.com

How many pennies equal one nickel? Drag the correct number of pennies into the box.

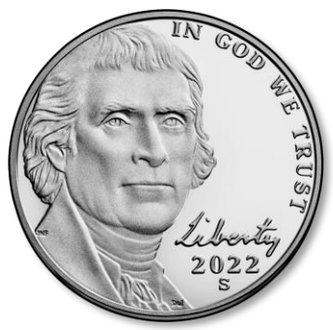

=

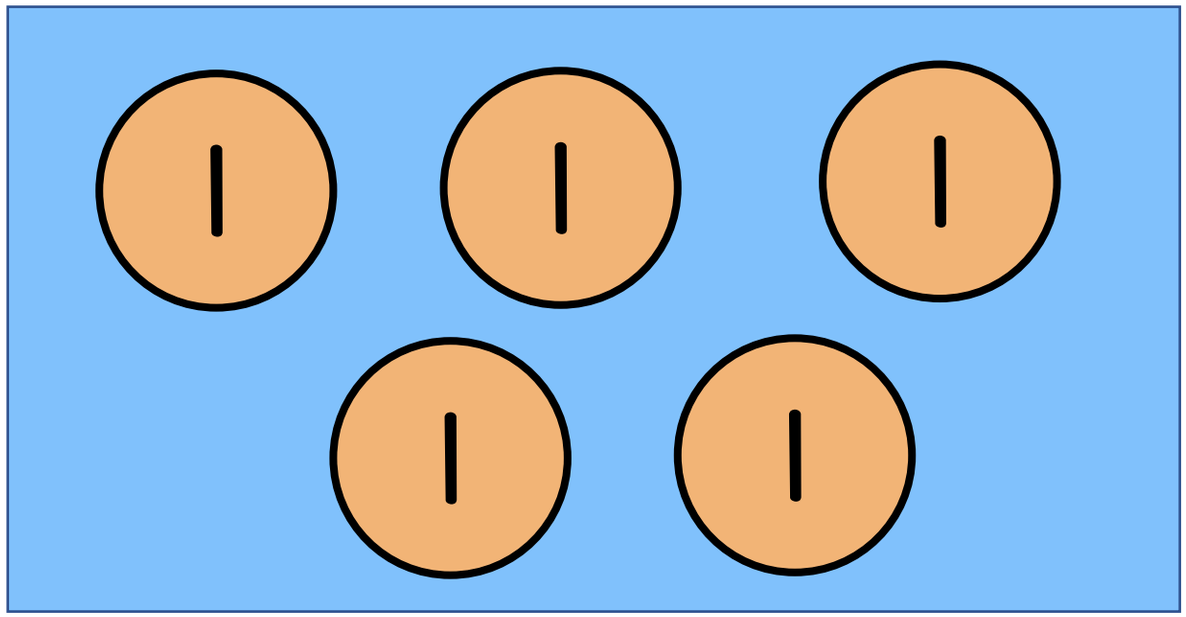

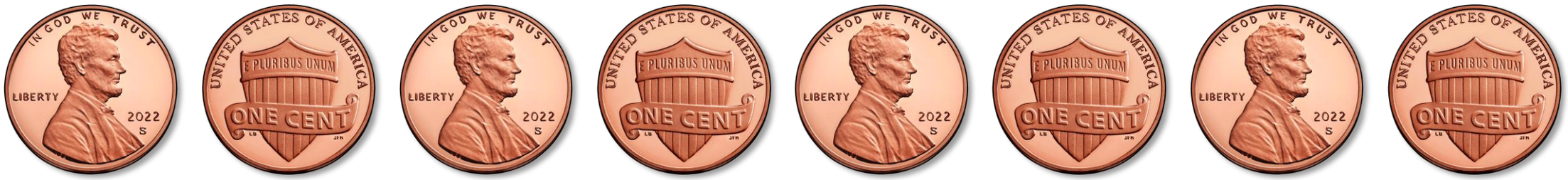

Which box has the correct amount of money to buy the grapes?

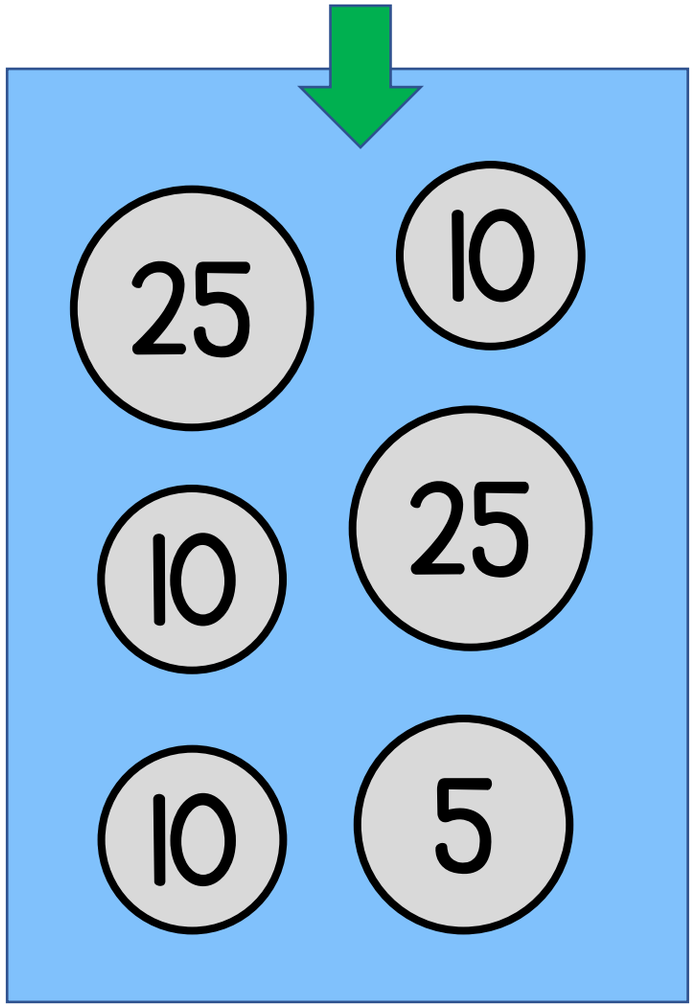

$0.85

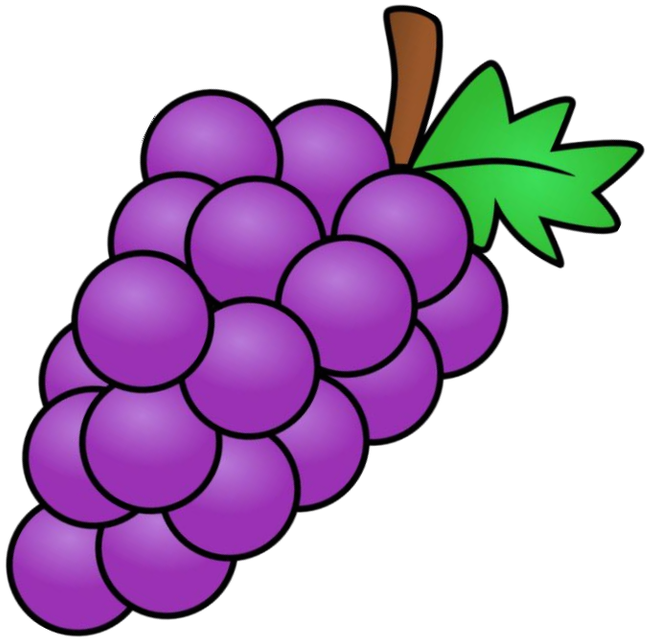

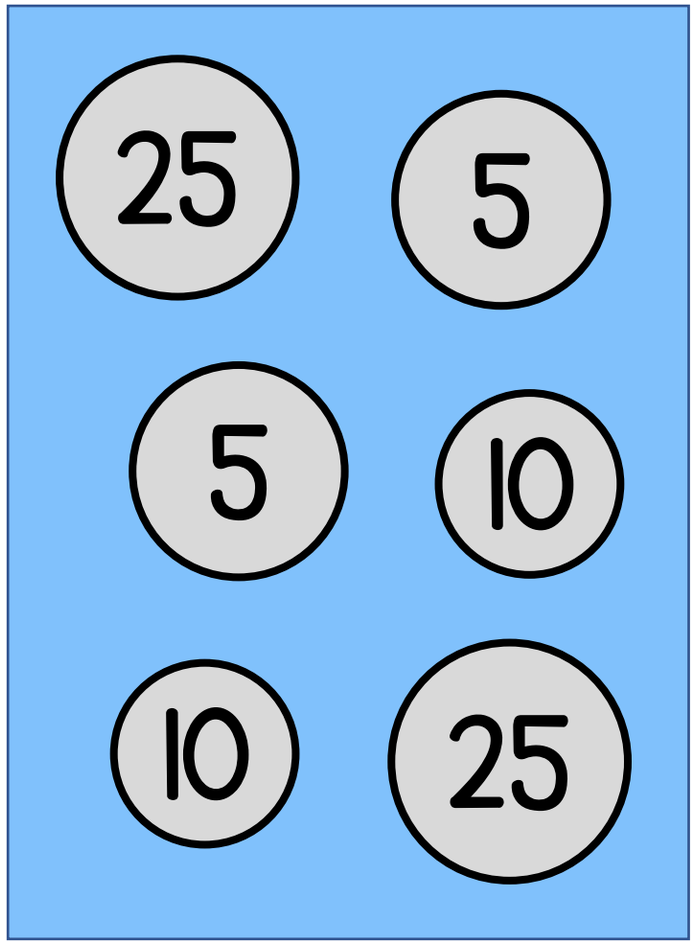

Drag the grapes to the box with the correct answer.

©2022 Laura Candler's Teaching Resources - www.lauracandlerontpt.com

Which box has the correct amount of money to buy the whistle?

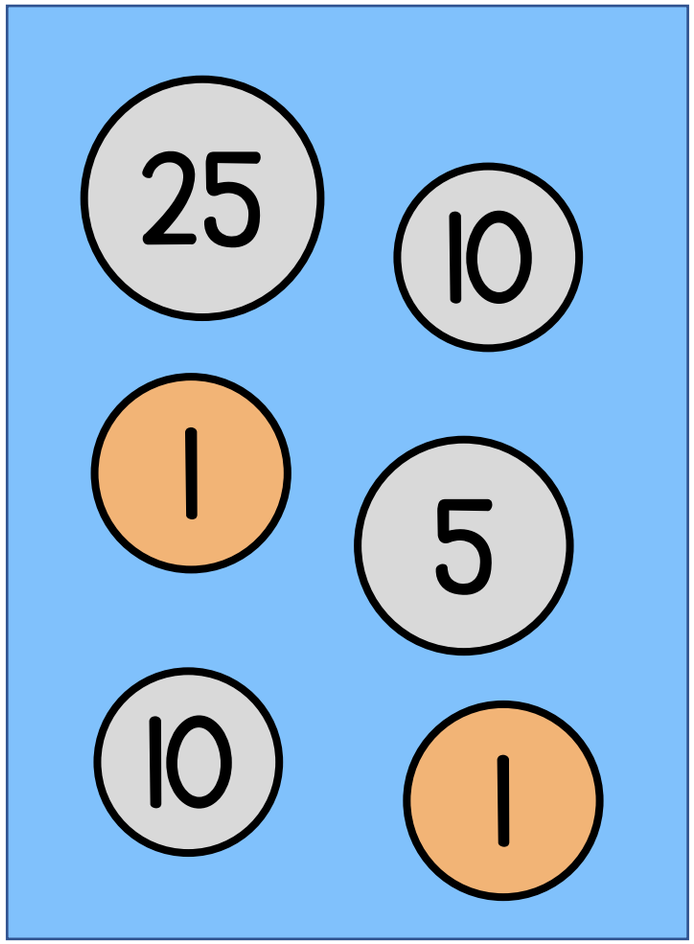

$0.42

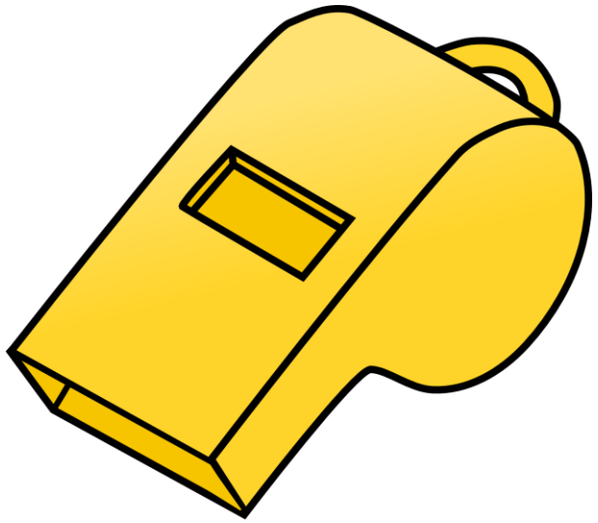

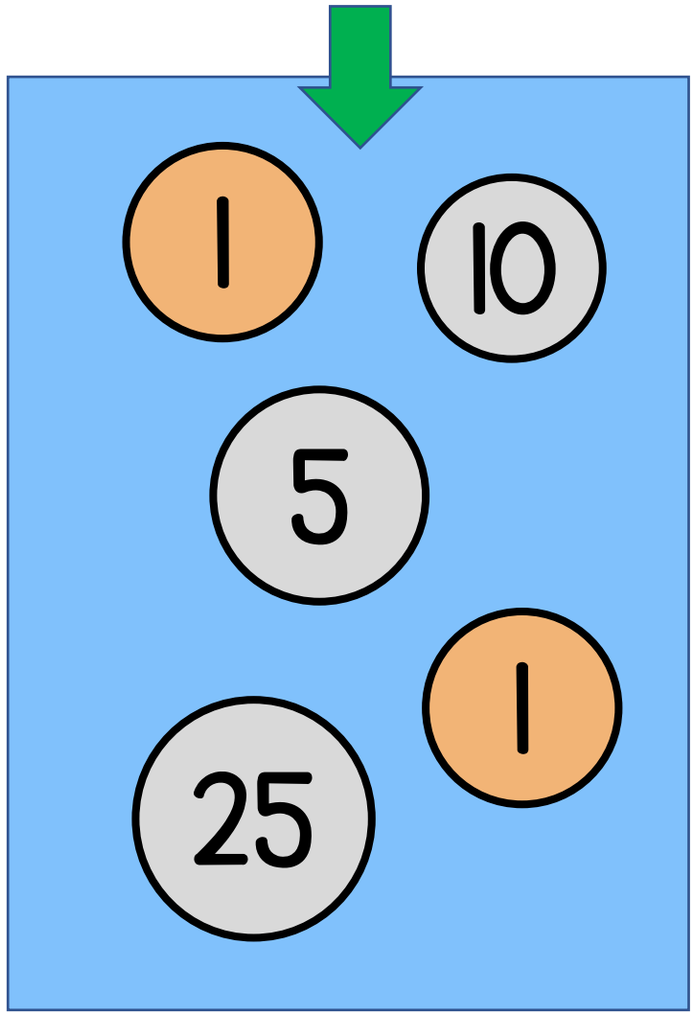

Drag the whistle to the box with the correct answer.

©2022 Laura Candler's Teaching Resources - www.lauracandlerontpt.com

Which box has the correct amount of money to buy the popcorn?

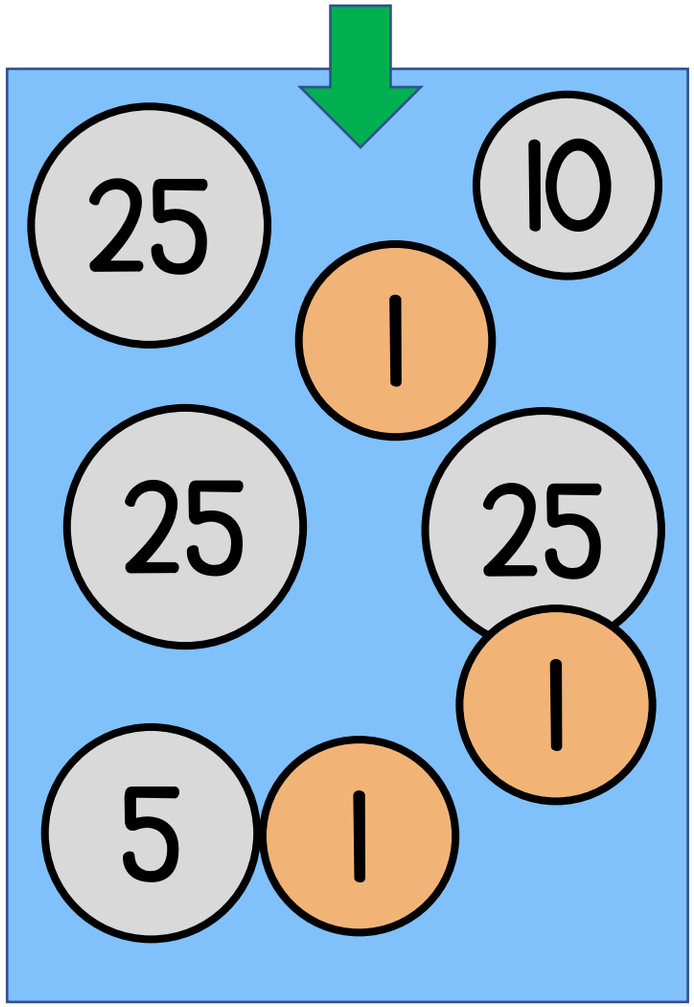

$0.93

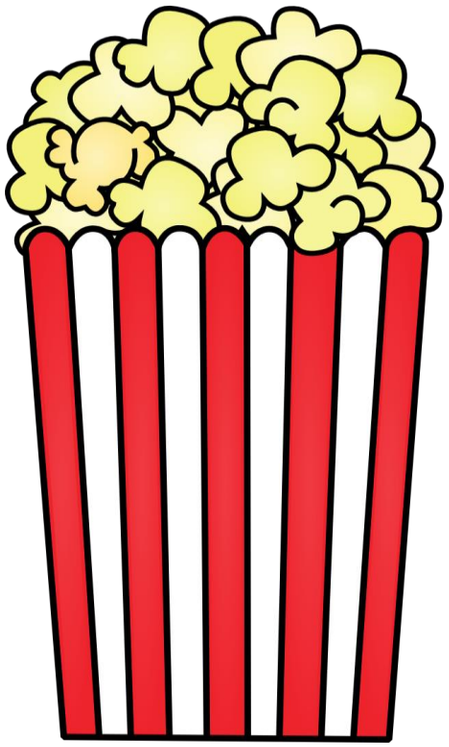

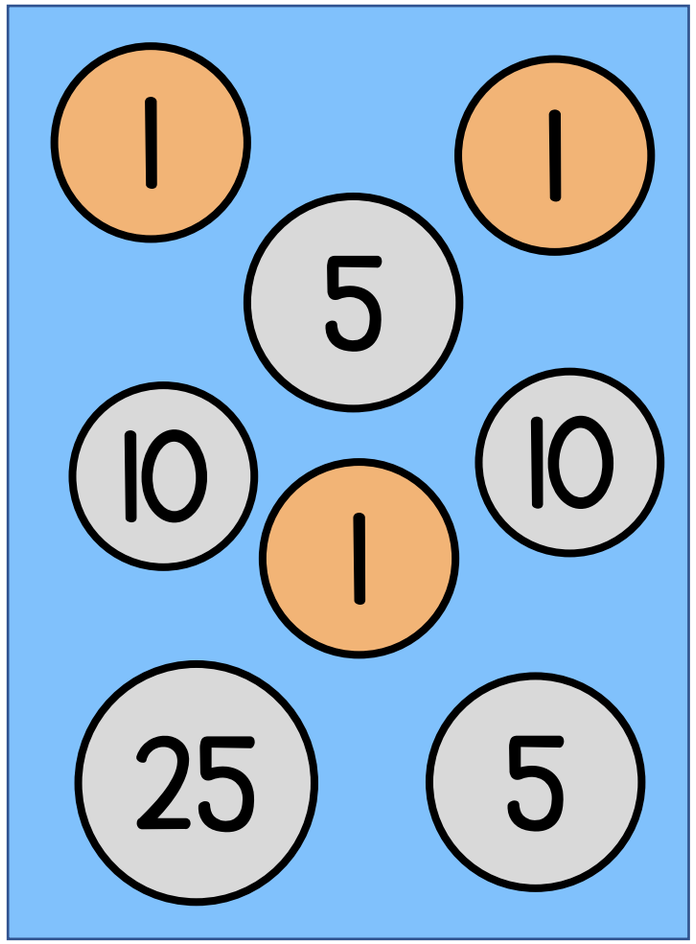

Drag the popcorn to the box with the correct answer.

©2022 Laura Candler's Teaching Resources - www.lauracandlerontpt.com

Which box has the correct amount of money to buy the bell?

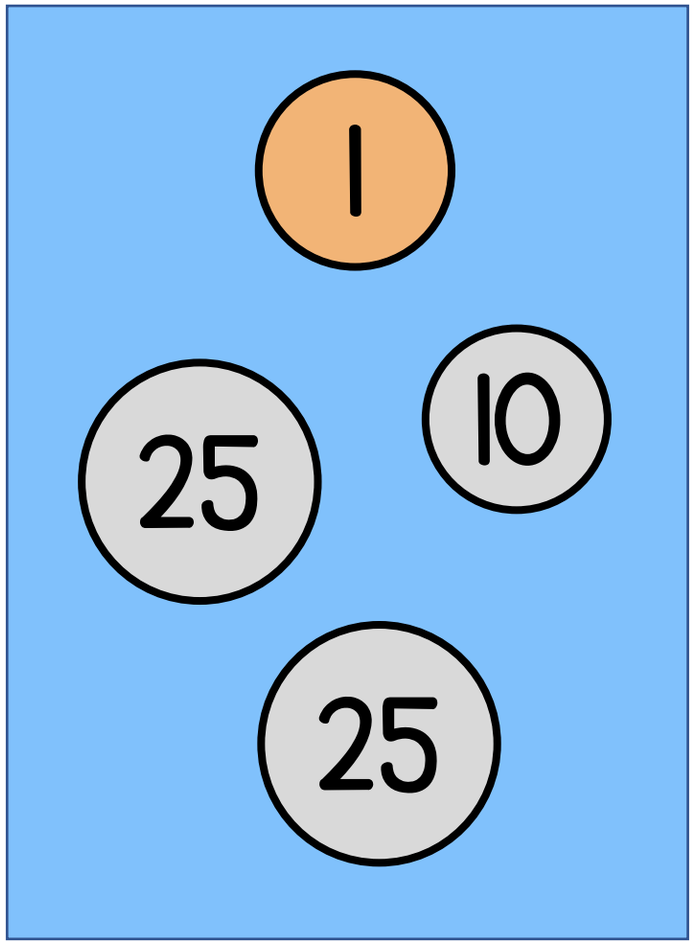

$0.56

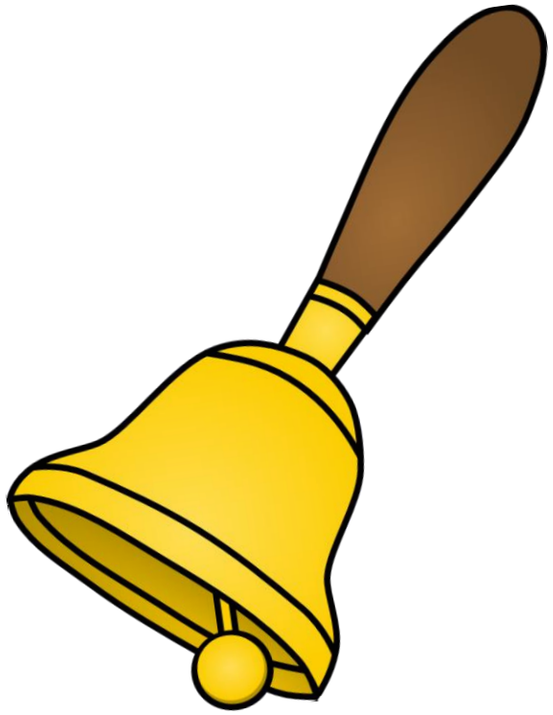

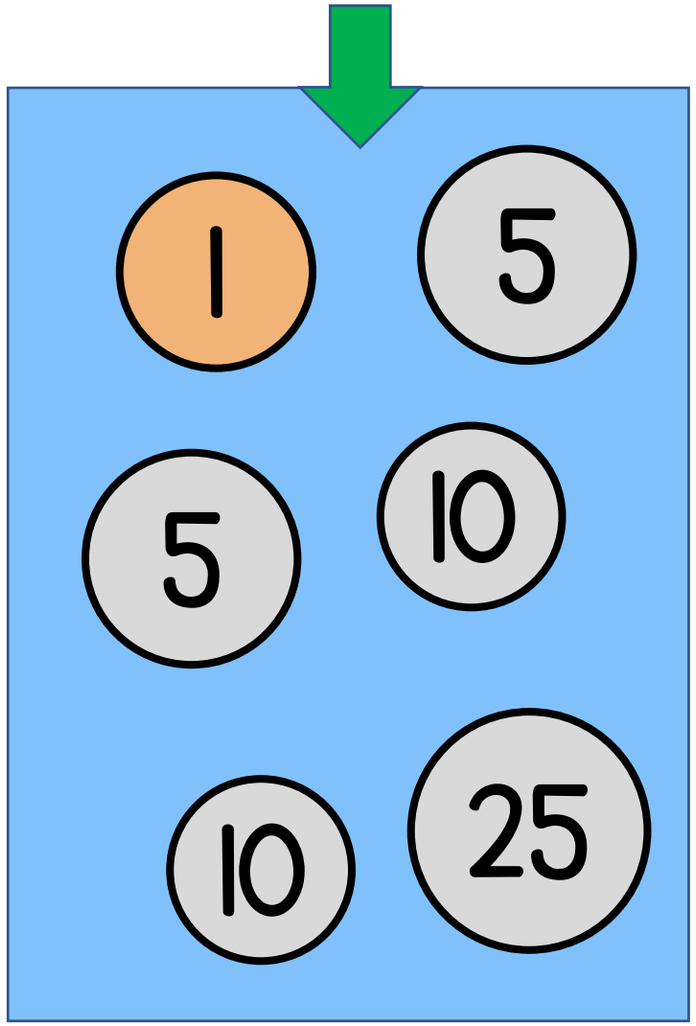

Drag the bell to the box with the correct answer.

©2022 Laura Candler's Teaching Resources - www.lauracandlerontpt.com

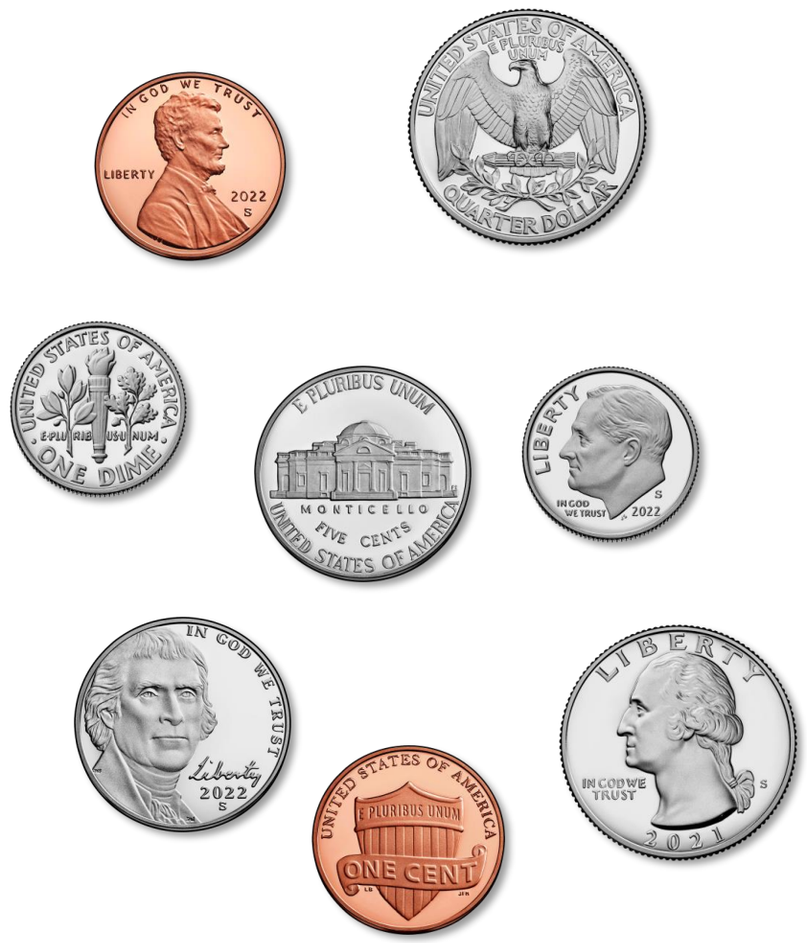

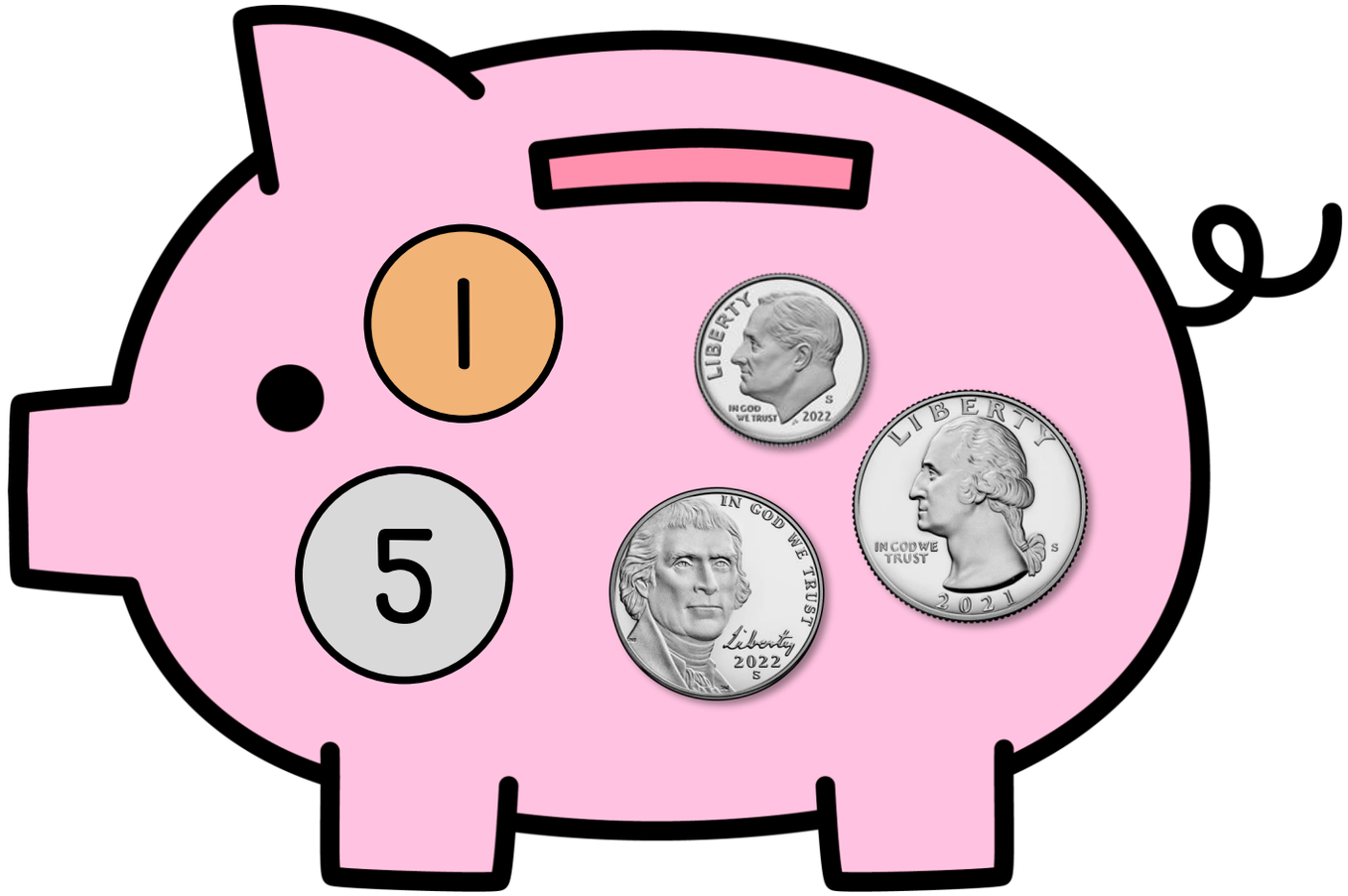

James has 3 coins in his piggy bank. Drag 2 more coins into his piggy bank to make a total of $0.46.

©2022 Laura Candler's Teaching Resources - www.lauracandlerontpt.com

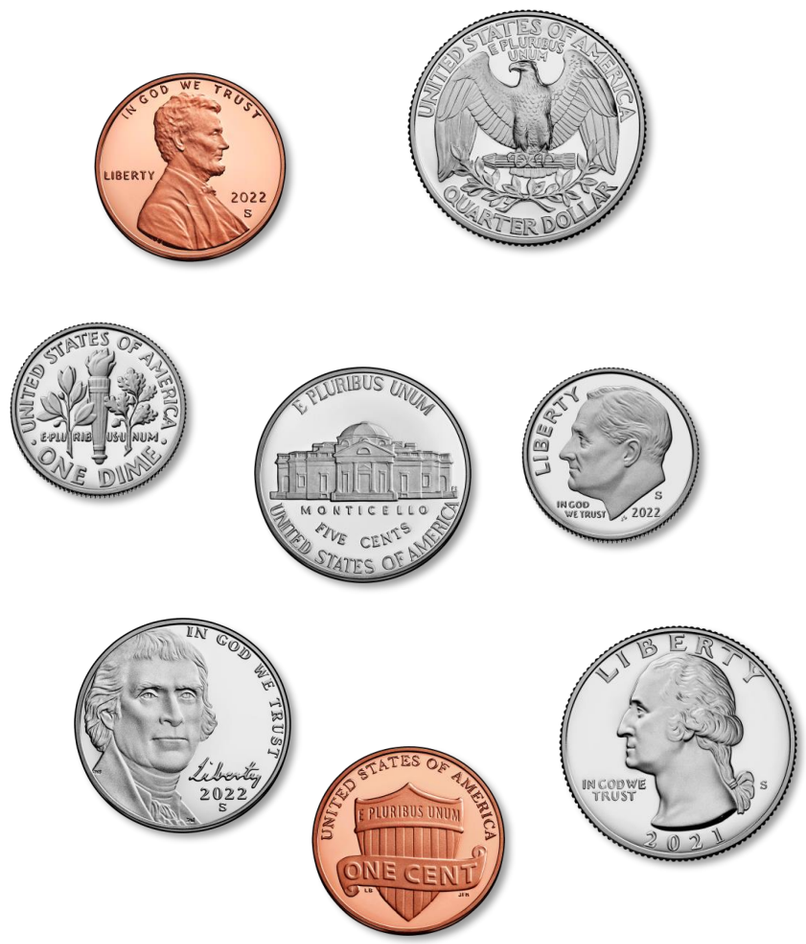

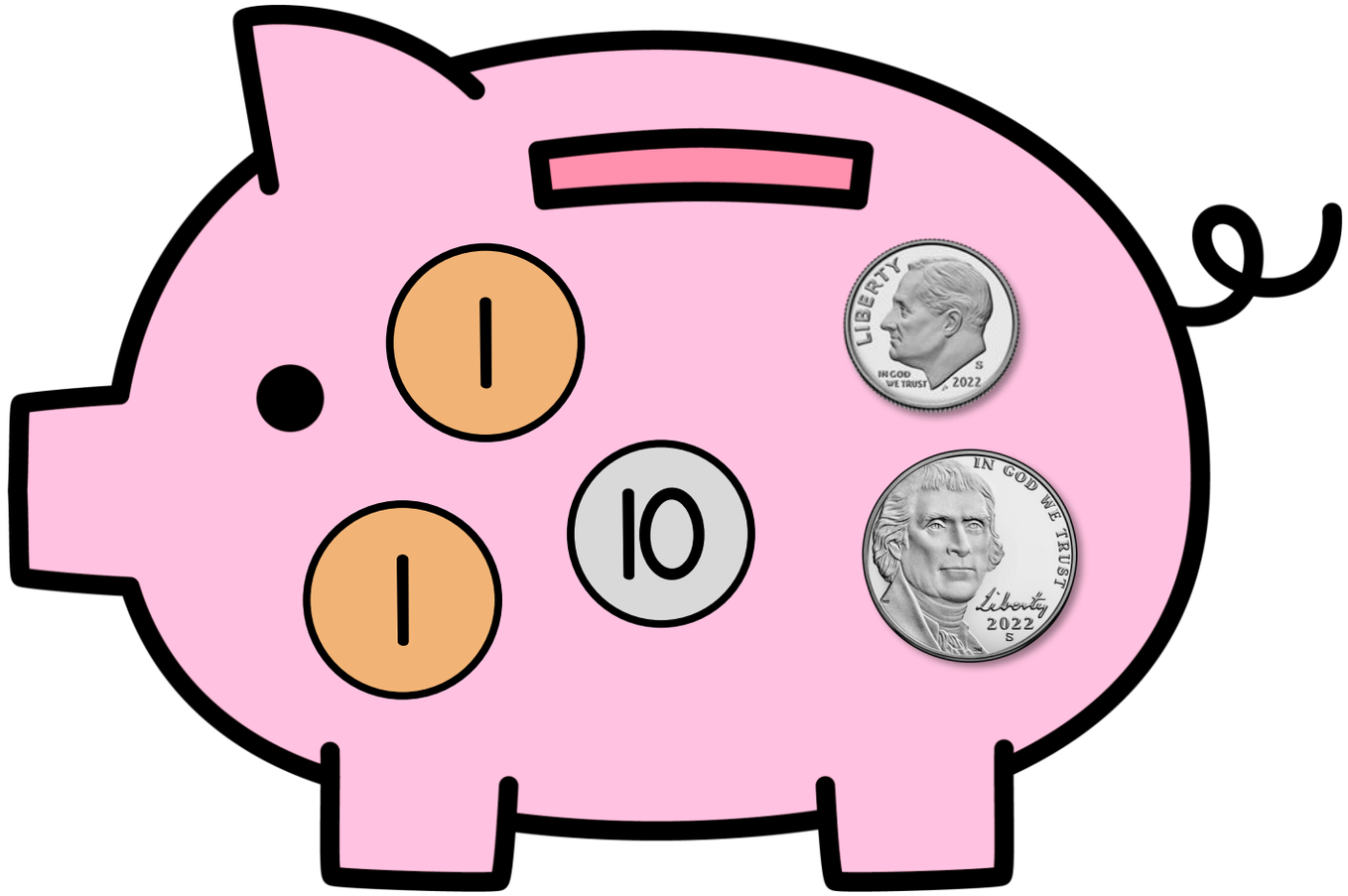

Ava has 2 coins in her piggy bank. Drag 3 more coins into her piggy bank to make a total of $0.27.

©2022 Laura Candler's Teaching Resources - www.lauracandlerontpt.com

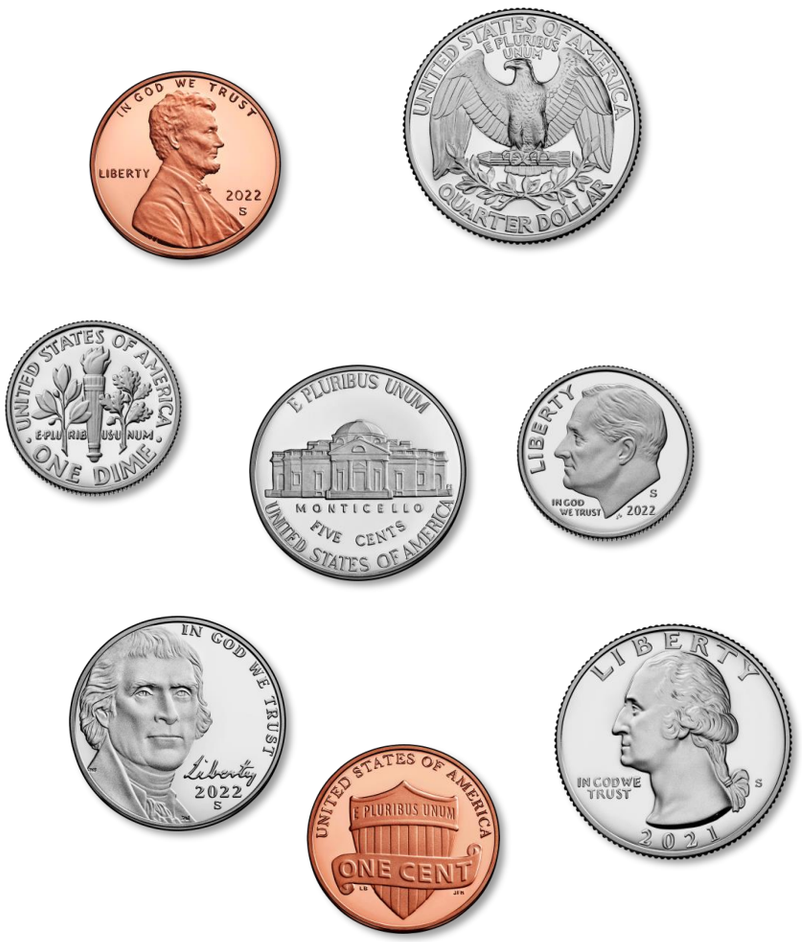

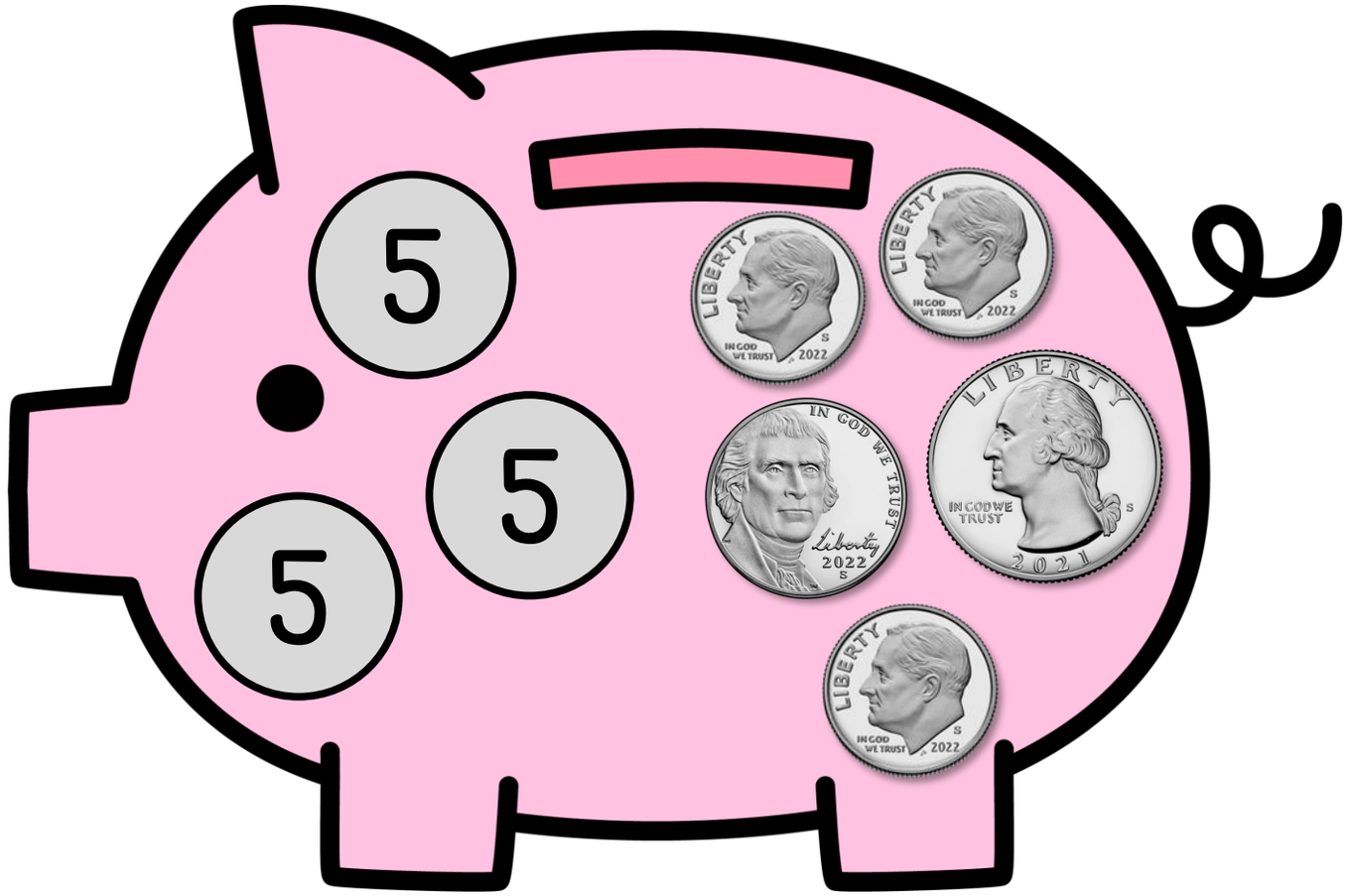

Nora has 5 coins in her piggy bank. Drag 3 more coins into the piggy bank to make a total of 75¢.

©2022 Laura Candler's Teaching Resources - www.lauracandlerontpt.com

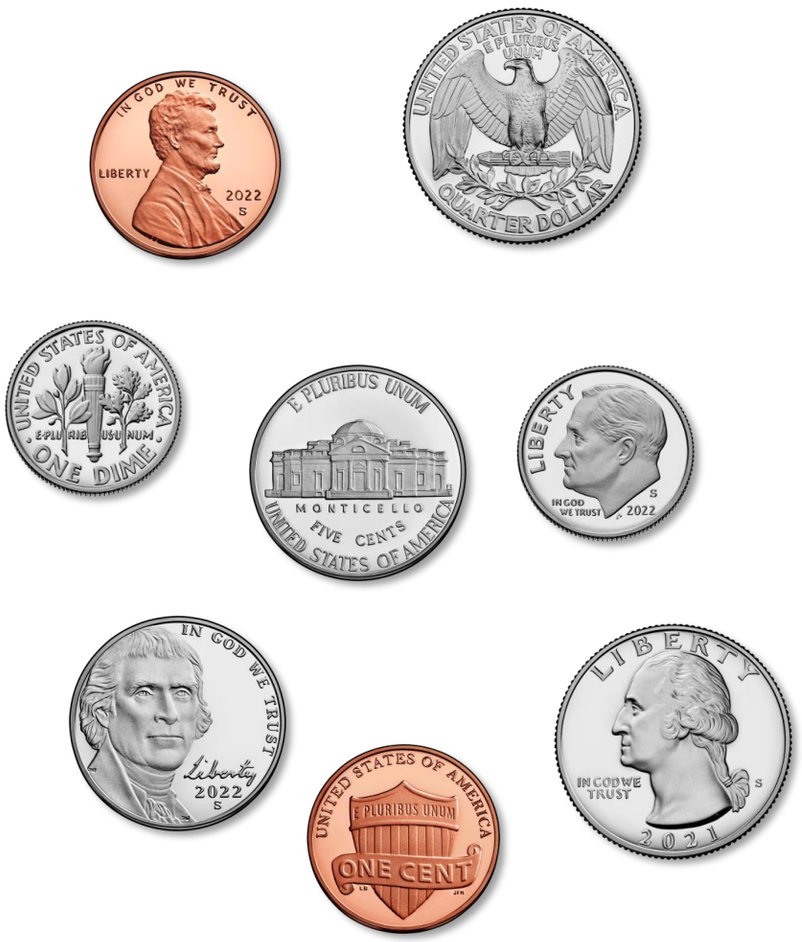

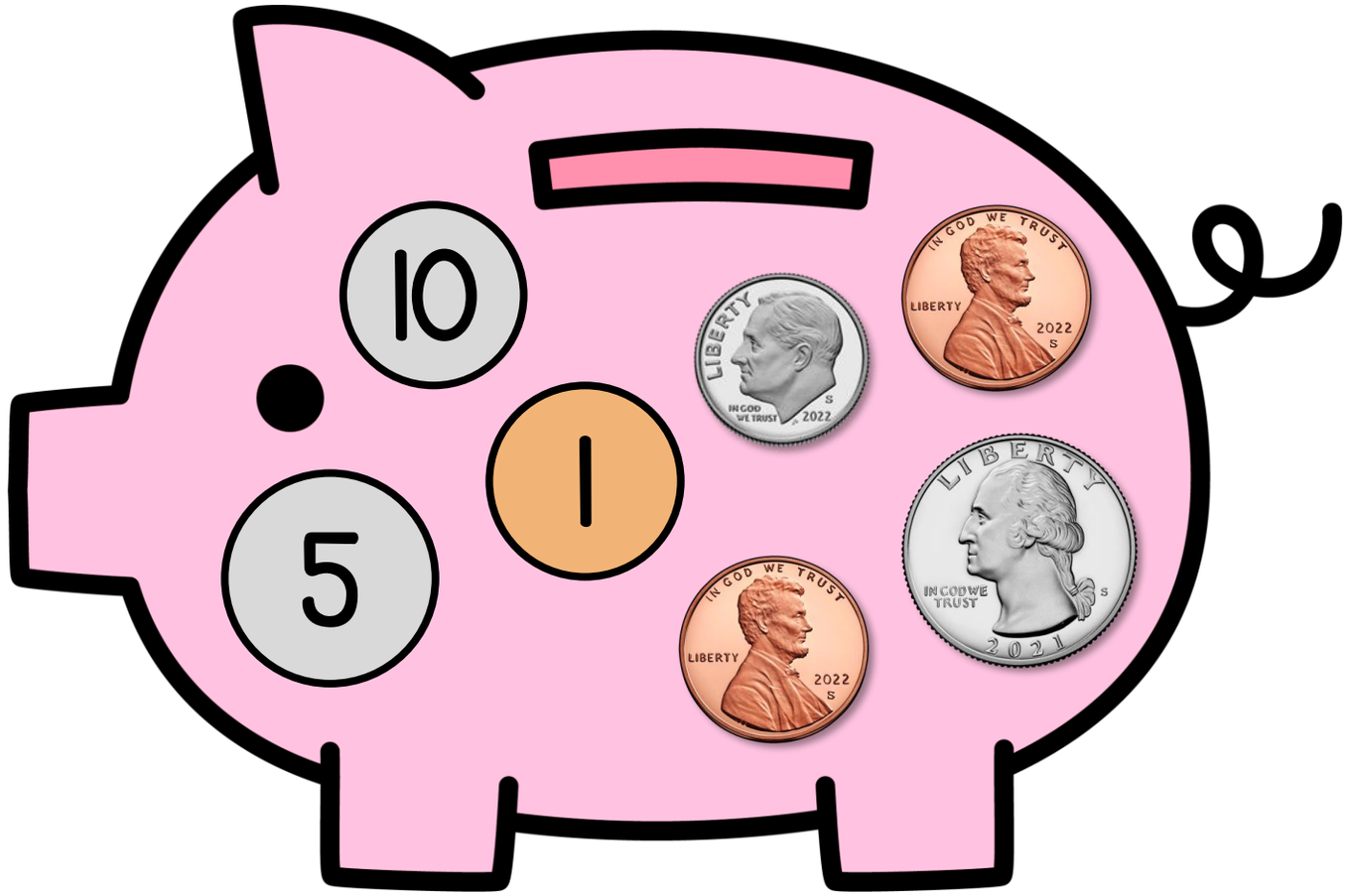

Lucas has 4 coins in his piggy bank. Drag 3 more coins into the piggy bank to make a total of 58¢.

©2022 Laura Candler's Teaching Resources - www.lauracandlerontpt.com